Downloaded from Stanmorephysics.com

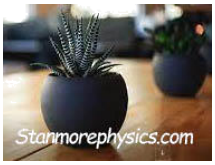

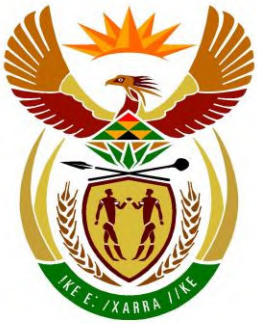

basic education

Department:
Basic Education
REPUBLIC OF SOUTH AFRICA

SENIOR CERTIFICATE/
NATIONAL SENIOR CERTIFICATE

GRADE 12

GEOGRAPHY P1

NOVEMBER 2020(2)

MARKS: 225

TIME: 3 hours

This question paper consists of 15 pages and a 12-page annexure.

Copyright reserved

Downloaded from Stanmorephysics.com

INSTRUCTIONS AND INFORMATION

1. This question paper consists of FOUR questions.
2. Answer ANY THREE questions of 75 marks each.
3. All diagrams are included in the ANNEXURE.
4. Leave a line between the subsections of questions answered.
5. Start EACH question at the top of a NEW page.
6. Number the answers correctly according to the numbering system used in this question paper.
7. Do NOT write in the margins of the ANSWER BOOK.
8. Draw fully labelled diagrams when instructed to do so.
9. Answer in FULL SENTENCES, except when you have to state, name, identify or list.
10. Indicate the unit of measurement or compass direction when quoting figures or values in your answer, e.g. 45 m, 1 020 hPa, 14 °C and north (N).
11. Use full sentences when answering paragraph-type questions.
12. Write neatly and legibly.

Downloaded from Stanmorephysics.com

SECTION A: CLIMATE, WEATHER AND GEOMORPHOLOGY

QUESTION 1

1.1 Refer to FIGURE 1.1 showing air movement associated with valley climates. Match the descriptions below with winds A and B. Write only the letter A or B next to the question numbers (1.1.1 to 1.1.7) in the ANSWER BOOK, e.g. 1.1.8 B.

1.1.1 The air movement associated with upslope flow

1.1.2 Air movement that occurs at the night

1.1.3 Air movement that originates due to the rate of insolation

1.1.4 Air movement that mostly reduces air pollution at the bottom of the valley

1.1.5 Air movement associated with dense, heavy air

1.1.6 Air movement associated with the formation of frost on the valley floor

1.1.7 The direction of air movement determined by gravitational forces

(7 x 1) (7)

1.2 Choose a term from COLUMN B that matches the characteristic/description in COLUMN A. Write only the letter (A–I) next to the question numbers (1.2.1 to 1.2.8) in the ANSWER BOOK, e.g. 1.2.9 J.

COLUMN A		COLUMN B	
1.2.1	Drainage pattern that is common along steep slopes of ridge or hills	A	trellis
1.2.2	Drainage pattern found in areas where glaciers have occurred	B	dendritic
1.2.3	The main stream has right angle bends in this drainage pattern	C	radial
1.2.4	Drainage pattern associated with streams that flow towards a central low-lying area	D	rectangular
1.2.5	Drainage pattern associated with a dome feature	E	deranged
1.2.6	Drainage pattern that originates in areas with alternative layers of hard and soft rock	F	antecedent
1.2.7	Drainage pattern that is usually uniform and tributaries join at acute angles	G	centripetal
1.2.8	The river is younger than the underlying rock structure over which it flows	H	superimposed
		I	parallel

Stanmorephysics.com

(8 x 1) (8)

Downloaded from Stanmorephysics.com

1.3 FIGURE 1.3 shows a mid-latitude cyclone on a synoptic weather map of Southern Africa.

1.3.1 Give evidence from the diagram that suggests that weather system **A** is a mid-latitude cyclone. (1 x 1) (1)

1.3.2 Why does this weather system originate at the polar front? (1 x 2) (2)

1.3.3 Give a reason for the direction of movement of this weather system. (1 x 2) (2)

1.3.4 Why is the cold front associated with severe weather conditions? (1 x 2) (2)

1.3.5 Explain the formation of the stage of development shown in FIGURE 1.3 of the mid-latitude cyclone. (4)

1.3.6 Why does the cold front of the mid-latitude cyclone have a positive impact on agricultural activities in the Western Cape? (2 x 2) (4)

1.4 FIGURE 1.4 shows the presence of a line thunderstorm across South Africa.

1.4.1 Does the line thunderstorm obtain its source of moisture from ocean **A** or **B**? (1 x 1) (1)

1.4.2 Why is cold, dry air fed in from the South Atlantic High-Pressure Cell? (1 x 2) (2)

1.4.3 Explain how the formation of the moisture front at **C** results in line thunderstorms. (2 x 2) (4)

1.4.4 In a paragraph of approximately EIGHT lines, explain the destructive (harmful) nature of line thunderstorms. (4 x 2) (8)

1.5 FIGURE 1.5 is an extract on deltas.

1.5.1 Where do deltas form? (1 x 1) (1)

1.5.2 What evidence in the extract indicates that deltas are densely populated? (1 x 1) (1)

1.5.3 According to the extract, how are cities disturbing the natural formation of deltas? (1 x 1) (1)

1.5.4 Discuss the importance of protecting deltas. (2 x 2) (4)

1.5.5 A recent environmental impact assessment has highlighted concerns about the future sustainability of deltas. In a paragraph of approximately EIGHT lines, suggest strategies to protect areas like deltas from the negative impact of human activities. (4 x 2) (8)

Downloaded from Stanmorephysics.com

1.6 Refer to FIGURE 1.6 showing river rejuvenation.

1.6.1 What is *river rejuvenation*? (1 x 1) (1)

1.6.2 Which stage (course) of the river is illustrated in FIGURE 1.6? (1 x 1) (1)

1.6.3 Give evidence from FIGURE 1.6 to support your answer to QUESTION 1.6.2. (1 x 1) (1)

1.6.4 Why is there an increase in the rate of erosion in the river after rejuvenation? (2 x 2) (4)

1.6.5 Identify the changes to the following features after river rejuvenation took place:

(a) River channel (1 x 2) (2)

(b) Meander (1 x 2) (2)

1.6.6 Discuss the possible negative impact of river rejuvenation on storage dams in the lower course after the point of rejuvenation (knickpoint). (2 x 2) (4)

[75]

Downloaded from Stanmorephysics.com

QUESTION 2

2.1 Refer to FIGURE 2.1 showing a high pressure and low pressure cell in the Southern Hemisphere. Match the statements below with the **high pressure cell** or **low pressure cell**. Write down your answer next to the question numbers (2.1.1 to 2.1.8) in the ANSWER BOOK, e.g. 2.1.9 low-pressure cell.

2.1.1 Associated with rising air

2.1.2 Air diverges on the surface from this pressure cell

2.1.3 Associated with the clockwise movement of air

2.1.4 Unstable weather conditions over the interior

2.1.5 Associated with ridging

2.1.6 Associated with heavy rain and hail

2.1.7 Dominates the land in winter

2.1.8 Berg wind conditions develop when it interacts with a coastal low

(8 x 1) (8)

2.2 Choose a concept/term from COLUMN B that matches the description in COLUMN A. Write only the letter (A–H) next to the question numbers (2.2.1 to 2.2.7) in the ANSWER BOOK, e.g. 2.2.8 I.

COLUMN A		COLUMN B	
2.2.1	Area drained by a river and its tributaries	A	catchment area
2.2.2	High-lying area that separates two different drainage basins	B	interfluve
2.2.3	Starting point of a river	C	confluence
2.2.4	Term that describes the main river and its tributaries	D	drainage basin
2.2.5	Point where the river enters the sea	E	river system
2.2.6	Elevated land that separates streams in the same drainage basin	F	watershed
2.2.7	Point along the river where two or more streams meet	G	river source
		H	river mouth

(7 x 1) (7)

Downloaded from Stanmorephysics.com

2.3 Refer to FIGURE 2.3, which shows the path of a tropical cyclone.

2.3.1 Give evidence that this tropical cyclone is in the Southern Hemisphere. (1 x 1) (1)

2.3.2 Why is the Mozambique Channel usually ideal for the increase in temperature within the tropical cyclone? (1 x 2) (2)

2.3.3 Explain how the intensity of the tropical cyclone increased as it moved from area **A** to area **B**. (2 x 2) (4)

2.3.4 Discuss the conditions that could have caused the cyclone to weaken as it reached area **C**. (2 x 2) (4)

2.3.5 Evaluate the physical (natural) negative impact of tropical cyclones along the coastline of Mozambique. (2 x 2) (4)

2.4 Refer to FIGURE 2.4, an extract based on urban heat islands.

2.4.1 Define the concept *urban heat island*. (1 x 1) (1)

2.4.2 Give TWO quotations from the extract that suggests that poor planning is responsible for increasing temperatures in cities. (2 x 1) (2)

2.4.3 Why is the urban heat island effect more concentrated at night? (2 x 2) (4)

2.4.4 In a paragraph of approximately EIGHT lines, provide sustainable green strategies, as referred to in the extract, that can reduce the heat island effect. (4 x 2) (8)

2.5 Refer to FIGURE 2.5, which shows river capture (stream piracy).

2.5.1 Define the concept *river capture* as shown in sketch **B**. (1 x 1) (1)

2.5.2 Identify features **1** and **2** of river capture in sketch **B**. (2 x 1) (2)

2.5.3 What could have caused the captor stream to erode through the watershed? (2 x 1) (2)

2.5.4 Explain the process that resulted in the formation of the misfit stream. (2 x 2) (4)

2.5.5 Describe the change in the flow characteristics of the captor stream. (3 x 2) (6)

2.6 FIGURE 2.6 shows a river profile.

2.6.1 Is the river profile in FIGURE 2.6 graded or ungraded? (1 x 1) (1)

2.6.2 Give evidence for your answer to QUESTION 2.6.1. (1 x 2) (2)

2.6.3 Why will there be more erosion than deposition at **A**? (2 x 2) (4)

2.6.4 In a paragraph of approximately EIGHT lines, explain the fluvial processes that a river undergoes to reach a graded profile. (4 x 2) (8)

[75]

Downloaded from Stanmorephysics.com

SECTION B: RURAL AND URBAN SETTLEMENTS AND SOUTH AFRICAN ECONOMIC GEOGRAPHY

QUESTION 3

3.1 Refer to FIGURE 3.1 showing models of urban structure. Choose the correct answer from the options given in brackets to make the statement TRUE. Write only your answer next the question numbers (3.1.1 to 3.1.7) in the ANSWER BOOK, e.g. 3.1.8 concentric zone.

3.1.1 The model which shows land use arranged in wedges is known as the (multiple nuclei/sector) model.

3.1.2 In the (multiple nuclei/concentric zone) model the CBD is the focal point around which the urban area develops.

3.1.3 Industries and low-cost housing develop along main roads or railways in the (concentric zone/sector) model.

3.1.4 The (sector/multiple nuclei) model is most applicable to modern cities.

3.1.5 The (sector/concentric zone) model does not consider development along transport routes.

3.1.6 Cities that have several focal points around which urban development occurs are examples of the (concentric zone/multiple nuclei) model.

3.1.7 The (sector/multiple nuclei) model displays characteristics of the concentric zone model. (7 x 1) (7)

3.2 Various options are provided as possible answers to the following statements. Choose the answer and write only the letter (A–D) next to the question numbers (3.2.1 to 3.2.8) in the ANSWER BOOK, e.g. 3.2.9 D.

3.2.1 The economic sector associated with the provision of transport is referred to as the … sector.

A primary
B secondary
C tertiary
D quaternary

3.2.2 The total value of all goods and services produced in one year within a country is called the …

A per capita income.
B gross domestic product.
C gross national product.
D gross domestic income.

Downloaded from Stanmorephysics.com

3.2.3 An example of an economic activity concerned with the extraction of raw material is ...

A transport.
B construction.
C mining.
D research.

3.2.4 An exchange of goods and services between countries is referred to as …

A international trade.
B domestic trade.
C foreign exchange.
D trade balance.

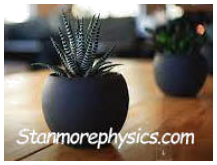

3.2.5 … refers to goods that are brought into the country.

A Exports
B Imports
C Market
D Trade

3.2.6 The domestic market is also known as the … market.

A regional
B foreign
C provincial
D home

3.2.7 Income generated by a country through exports refers to …

A per capita income.
B foreign exchange.
C export-orientated industries.
D export market.

3.2.8 An example of a quaternary economic activity is …

A fishing.
B ship building.
C service provision.
D research. (8 x 1) (8)

Downloaded from Stanmorephysics.com

3.3 Refer to FIGURE 3.3, a graph on rural depopulation.

3.3.1 Define the concept *rural depopulation*. (1 x 1) (1)

3.3.2 Determine the number of people living in the rural areas of South Africa in 2004. (1 x 1) (1)

3.3.3 Is the rural population showing an increase or a decrease from 2004 to 2020? (1 x 1) (1)

3.3.4 How will this trend (the answer to QUESTION 3.3.3) have a negative impact on the standard of living of the rural population? (2 x 2) (4)

3.3.5 Explain TWO social factors that contributed to rural depopulation in South Africa. (2 x 2) (4)

3.3.6 Suggest TWO sustainable strategies to encourage people to return to rural areas. (2 x 2) (4)

3.4 Refer to FIGURE 3.4, a cartoon based on an urban issue related to rapid urbanisation.

3.4.1 Identify the urban issue shown in the cartoon. (1 x 1) (1)

3.4.2 Give a reason for your answer to QUESTION 3.4.1. (1 x 2) (2)

3.4.3 Why is the urban issue in the cartoon common in most cities? (2 x 2) (4)

3.4.4 In a paragraph of approximately EIGHT lines, discuss the negative impact of this urban issue on motorists. (4 x 2) (8)

3.5 Refer to the extract in FIGURE 3.5 based on cattle farming in South Africa.

3.5.1 Identify ONE problem from the extract that poses a challenge to cattle farmers. (1 x 1) (1)

3.5.2 Why, according to the extract, is the Bonsmara breed ideal for cattle farming? (2 x 1) (2)

3.5.3 Suggest TWO ways in which the government can assist small-scale cattle farmers to increase beef production. (2 x 2) (4)

3.5.4 In a paragraph of approximately EIGHT lines, discuss how an increase in beef production can contribute to food security in South Africa. (4 x 2) (8)

Copyright reserved

Downloaded from Stanmorephysics.com

3.6 Refer to FIGURE 3.6 and study the information on the PWV (Gauteng) Industrial Region.

3.6.1 Which of the urban settlements in the PWV (Gauteng) Industrial Region shown in FIGURE 3.6 started out as a gold mining settlement? (1 x 1) (1)

3.6.2 Quote TWO statistics from FIGURE 3.6, which indicates that the PWV (Gauteng) Industrial Region is the economic heartland of South Africa. (2 x 1) (2)

3.6.3 Discuss TWO factors that have favoured the development of industries in the PWV (Gauteng) Industrial Region. (2 x 2) (4)

3.6.4 The PWV (Gauteng) Industrial Region faces many challenges, including high levels of unemployment and water shortages.

(a) Why has water supply hindered the development of the PWV (Gauteng) Industrial Region? (1 x 2) (2)

(b) How did the PWV (Gauteng) Industrial Region overcome the shortage of water supply for industries? (1 x 2) (2)

(c) Why does the PWV (Gauteng) Industrial Region face challenges of unemployment despite the high concentration of industries in this industrial region? (2 x 2) (4)

[75]

Downloaded from Stanmorephysics.com

QUESTION 4

4.1 Refer to FIGURE 4.1 showing rural settlement patterns and shapes. Choose the correct answer from the options given in brackets to make the statement TRUE. Write only your answer next the question numbers (4.1.1 to 4.1.8) in the ANSWER BOOK, e.g. 4.1.9 dispersed.

4.1.1 A (dispersed/nucleated) settlement pattern is associated with large machinery.

4.1.2 The settlement pattern that encourages more community activities is (nucleated/dispersed).

4.1.3 The lack of safety and an increased vulnerability to crime is more predominant in (nucleated/dispersed) settlement patterns.

4.1.4 (Nucleated/Dispersed) settlement patterns are commonly associated with privately owned land.

4.1.5 The settlement that develops at the intersection of transport routes has as a (linear/crossroads) shape.

4.1.6 (Circular/Linear) shaped settlements develop around a focal point.

4.1.7 A (circular/linear) shaped settlement forms along transport routes.

4.1.8 The settlement shape responsible for the greatest accessibility is a (linear/crossroads) settlement. (8 x 1) (8)

4.2 Various options are provided as possible answers to the following statements. Choose the answer and write only the letter (A–D) next to the question numbers (4.2.1 to 4.2.7) in the ANSWER BOOK, e.g. 4.2.8 D.

4.2.1 ... is the staple food of many people in South Africa.

A Fruit
B Maize
C Wheat
D Beef

4.2.2 Agricultural activities are associated with the ... economic sector.

A quaternary
B secondary
C tertiary
D primary

Downloaded from Stanmorephysics.com

4.2.3 … is when people in a country have access to enough nutritious food.

A Food insecurity
B Malnutrition
C Famine
D Food security

4.2.4 An advantage of genetically modified (GM) crops is that they ...

A have less nutritional value.
B produce more food per hectare.
C have a shorter storage life.
D are less expensive.

4.2.5 Monoculture is a characteristic of ... farming.

A small-scale
B traditional
C large-scale
D subsistence

4.2.6 Sugar cane farming is mainly practised in ...

A the Eastern Cape.
B the Western Cape.
C KwaZulu-Natal.
D North West.

4.2.7 ... are factors that favour agricultural production in South Africa.

A Floods and climate change
B Research and climatic differences
C Crime and labour strikes
D Fluctuating prices and subsistence farming (7 x 1) (7)

4.3 FIGURE 4.3 shows urban sprawl.

4.3.1 Define the concept *urban sprawl*. (1 x 1) (1)

4.3.2 Give evidence from FIGURE 4.3 that suggests that urban sprawl is taking place. (1 x 2) (2)

4.3.3 Why do local authorities find it difficult to control urban sprawl? (2 x 2) (4)

4.3.4 In a paragraph of approximately EIGHT lines, discuss the unfavourable environmental conditions caused by urban sprawl in the rural-urban fringe. (4 x 2) (8)

Downloaded from Stanmorephysics.com

4.4 Refer to FIGURE 4.4 based on an urban environmental justice issue.

4.4.1 Define the concept *environmental injustice*. (1 x 1) (1)

4.4.2 State the environmental injustice evident in FIGURE 4.4. (1 x 1) (1)

4.4.3 Give evidence from the photograph to support your answer to QUESTION 4.4.2. (1 x 1) (1)

4.4.4 Why is your answer to QUESTION 4.4.2 considered an environmental injustice? (2 x 2) (4)

4.4.5 Discuss how this environmental injustice will affect the local community. (2 x 2) (4)

4.4.6 Explain how local authorities can develop sustainable solutions to reduce the impact of this injustice issue on the environment. (2 x 2) (4)

4.5 FIGURE 4.5 is based on strategies for industrial development: the Saldanha Bay Industrial Development Zone (SBIDZ).

4.5.1 Name the new local investor in Saldanha Bay. (1 x 1) (1)

4.5.2 What will be the core function of the new investor in the Saldanha Bay IDZ? (1 x 1) (1)

4.5.3 State the physical (natural) factor that could have attracted the new investor to the Saldanha Bay IDZ. (1 x 1) (1)

4.5.4 Discuss how the new investment project in the Saldanha Bay IDZ would have a positive impact on transport infrastructure in the zone. (2 x 2) (4)

4.5.5 How will investments in the Saldanha Bay IDZ have an impact on the people seeking employment in this zone? (2 x 2) (4)

4.5.6 Suggest what social responsibility initiatives a new investment company should have towards the local community. (2 x 2) (4)

Downloaded from Stanmorephysics.com

4.6 Refer to FIGURE 4.6 based on the informal sector.

4.6.1 What example of informal trade, according to the extract, is shown in FIGURE 4.6? (1 x 1) (1)

4.6.2 How many people in South Africa are involved in the informal retail sector? (1 x 1) (1)

4.6.3 Quote evidence from the extract to suggest that the informal sector is a much easier option to gain employment. (1 x 1) (1)

4.6.4 According to the extract, why are so many women employed in the informal sector? (2 x 2) (4)

4.6.5 In a paragraph of approximately EIGHT lines, discuss the positive impact that the informal sector has on the economy of South Africa. (4 x 2) (8)

[75]

TOTAL: 225

Copyright reserved

Downloaded from Stanmorephysics.com

basic education

Department:
Basic Education
REPUBLIC OF SOUTH AFRICA

SENIOR CERTIFICATE/
NATIONAL SENIOR CERTIFICATE

GRADE 12

GEOGRAPHY P1

NOVEMBER 2020(2)

ANNEXURE

This annexure consists of 12 pages.

Copyright reserved

Downloaded from Stanmorephysics.com

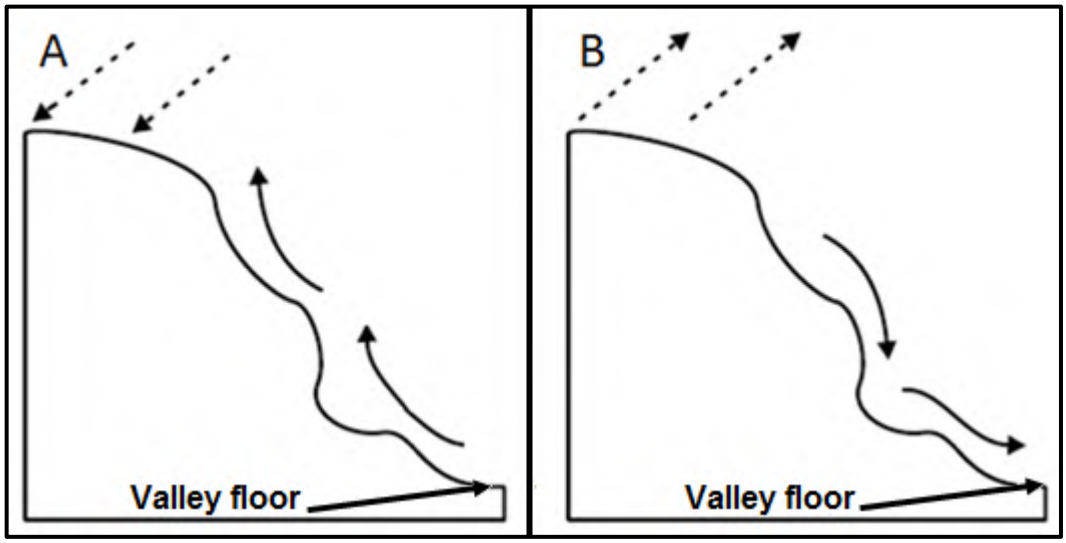

FIGURE 1.1: VALLEY CLIMATES

[Examiner's own sketch]

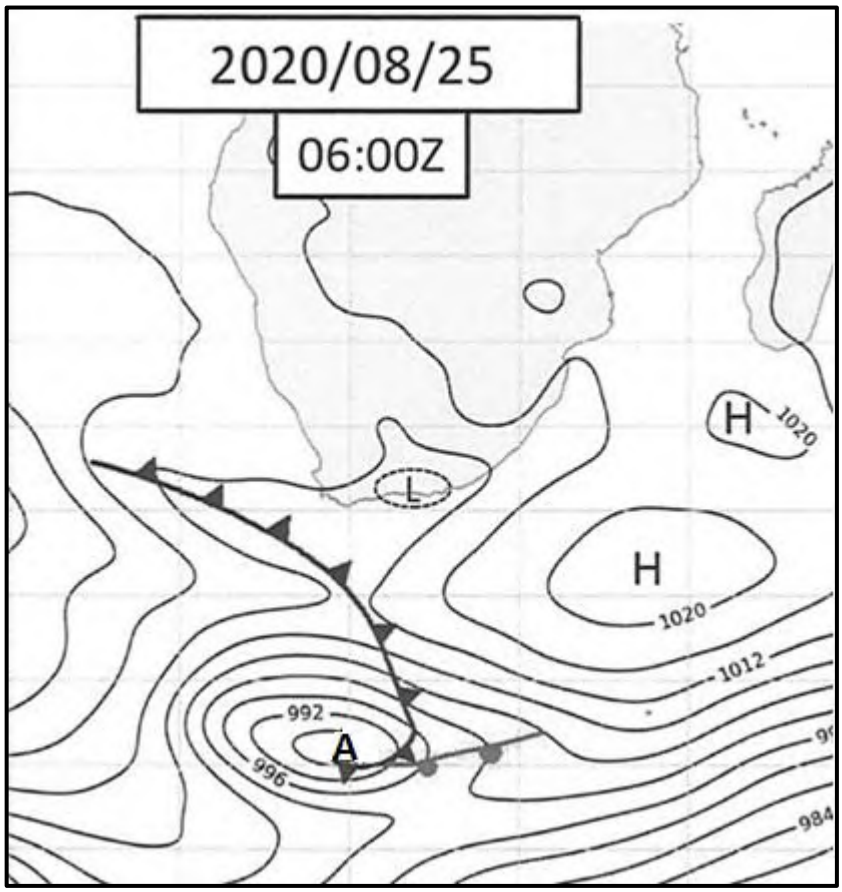

FIGURE 1.3: MID-LATITUDE CYCLONE

[Source: South African Weather Bureau]

Downloaded from Stanmorephysics.com

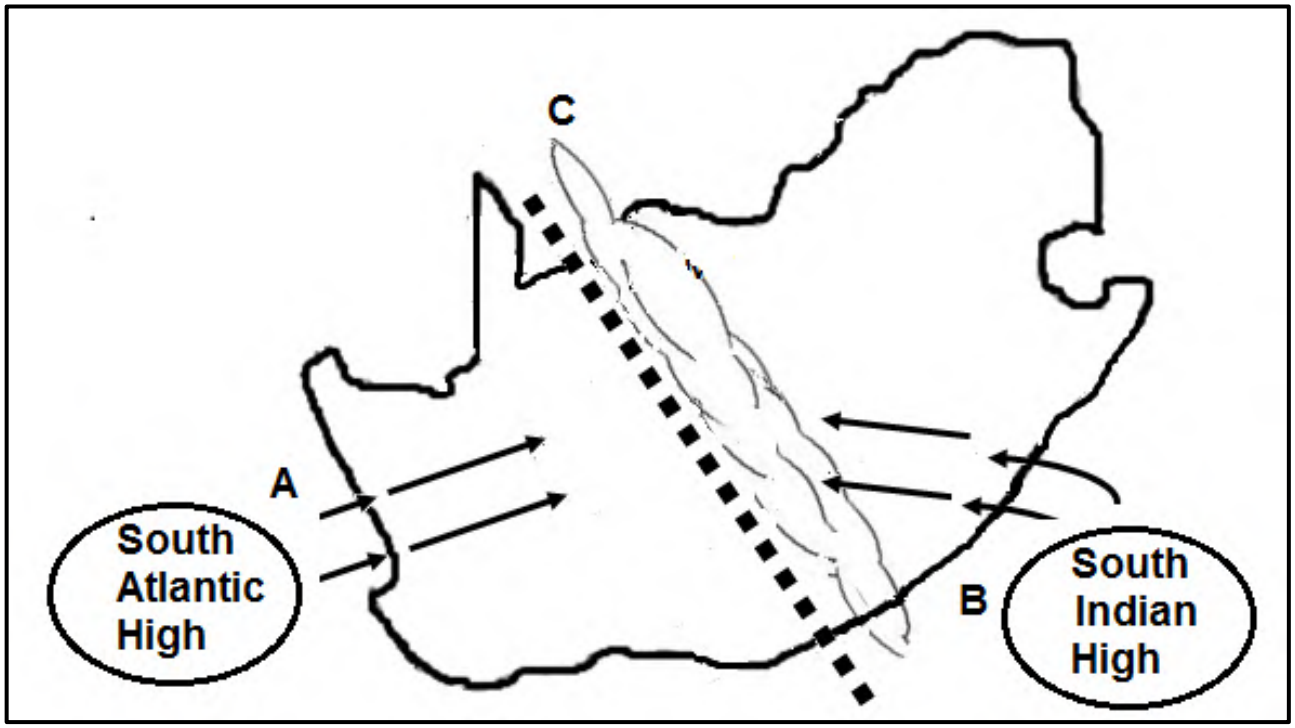

FIGURE 1.4: LINE THUNDERSTORM

[Source: Examiner's sketch]

FIGURE 1.5: DELTAS

DELTAS ARE SINKING

The world's river deltas take up less than 0,5% of the Earth's land area, but they are home to hundreds of millions of people. With fertile soils and easy access to the coast, deltas are important areas for food production. They also have unique ecosystems. Now many of the world's deltas are facing a crisis. Sea levels are rising as a result of climate change, while deltas are sinking.

As sediments in deltas compact under their own weight, deltas naturally sink. If left undisturbed, new river sediment can accumulate and help to maintain the delta surface above sea level.

But deltas are now subsiding much faster than they would do naturally. That's due to groundwater being pumped from aquifers (permeable rock) underneath them and used to irrigate crops and provide water for rapidly growing cities. Under these conditions, only the continued deposition of sediment on deltas can keep them from 'drowning'.

Difficult decisions need to be made about development priorities between countries upstream of deltas and those including the deltas themselves. There will be trade-offs to be made between hydropower, agricultural practices and delta sustainability.

[Source: https://www.asiatimes.com/2019/11/article/river-delta-changes-threaten-hundreds-of-millions/]

Downloaded from Stanmorephysics.com

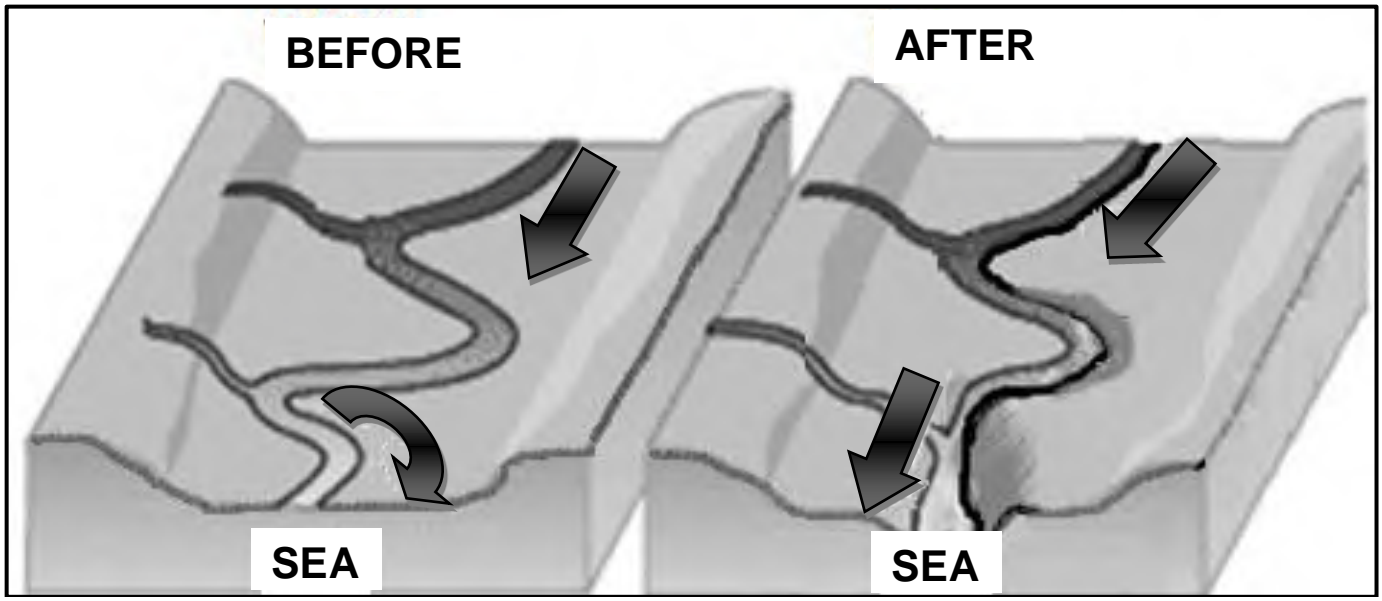

FIGURE 1.6: RIVER REJUVENATION

[Adapted from http://navneetsingh00215.blogspot.in]

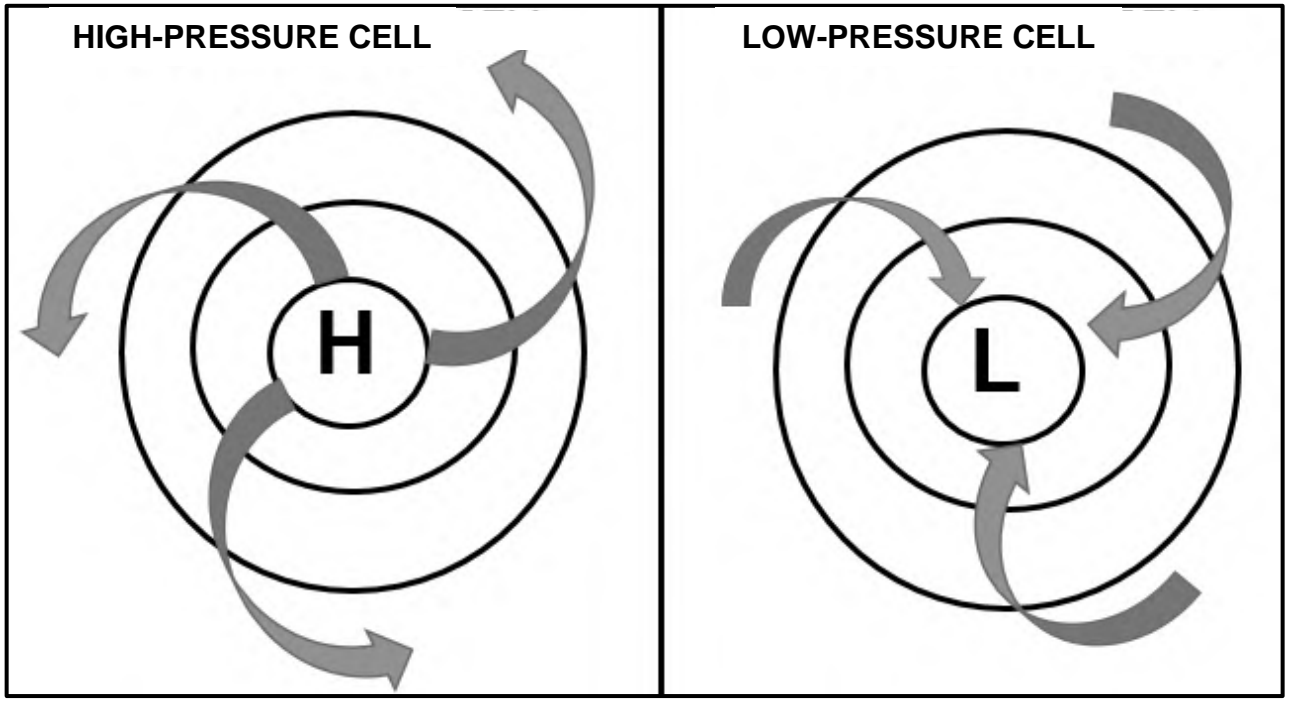

FIGURE 2.1: HIGH- AND LOW-PRESSURE CELLS IN THE SOUTHERN HEMISPHERE

[Source: Examiner's own sketch]

Downloaded from Stanmorephysics.com

FIGURE 2.3: TROPICAL CYCLONE

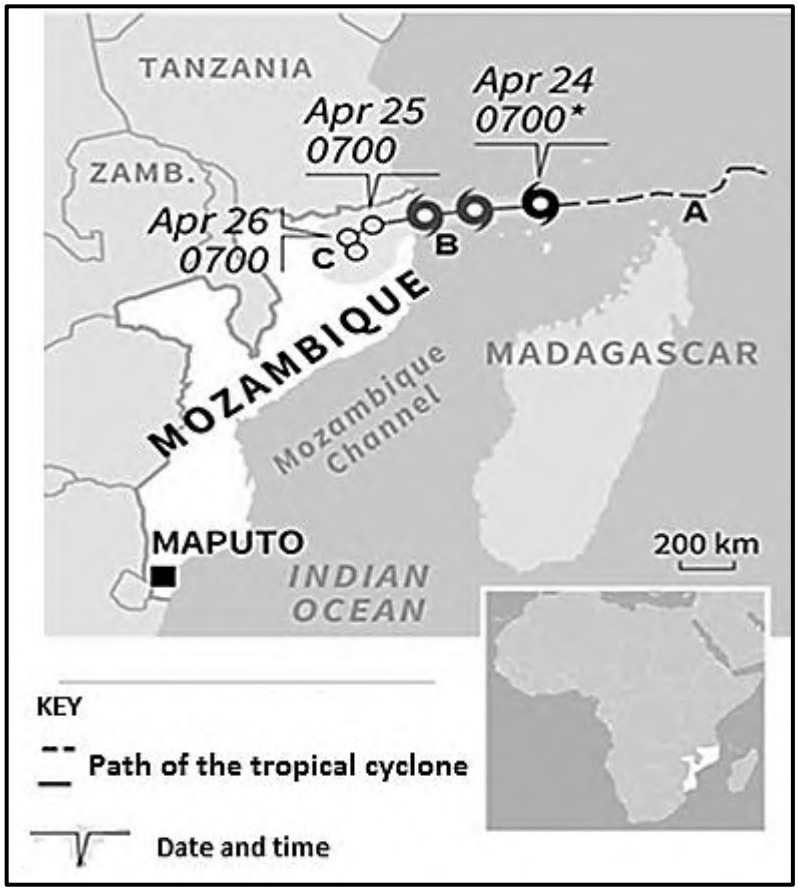

[Source: Meteo France]

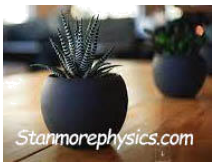

FIGURE 2.4: URBAN HEAT ISLANDS

CITY DWELLERS ARE BEARING THE BRUNT OF EXTREME TEMPERATURES

Thanks to a phenomenon that makes urban areas hotter than their surroundings, cities such as Pretoria are as much as 6 °C hotter than they could be.

The heat comes from decades of poor planning. Since the 1950s, the global focus of city infrastructure planning has been on cars and on getting as many people as possible into tall buildings (skyscrapers).

In South Africa's six big cities, this means tarred roads crisscrossing what used to be fields, big cement slabs providing parking for the cars, high-rise apartments and office blocks overcrowding their occupants. This both creates and traps heat, which leads to an urban heat island. This effect is worse at night, with cities storing heat.

The World Health Organisation (WHO) says urban heat islands, which both raise temperatures and trap pollutants, will have to disappear in this century if future generations are to live healthy lives in cities. A possible way of addressing the issue of heat islands is introducing 'green' strategies. Green strategies are sustainable and do not harm the environment.

[Adapted from https://mg.co.za/article/2016-01-16-beyond-the-inferno-how-sa-cities-must-green]

Downloaded from Stanmorephysics.com

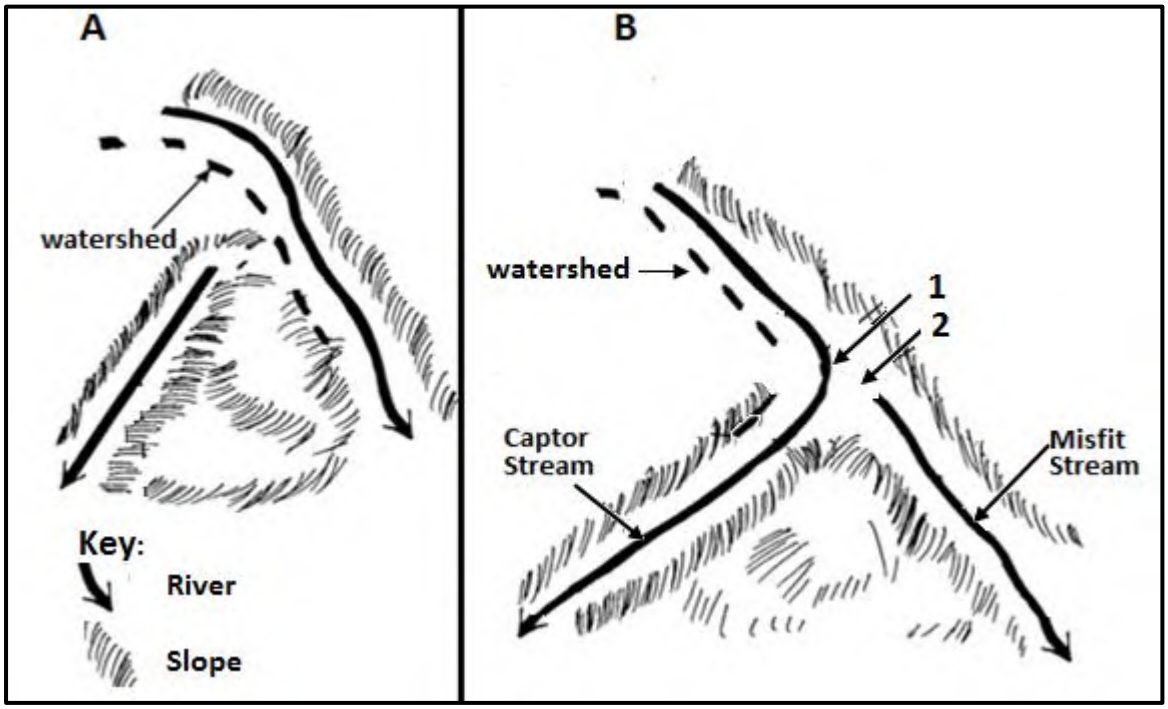

FIGURE 2.5: RIVER CAPTURE (STREAM PIRACY)

[Adapted from https://revision.co.ke/marking-schemes/kcse-cluster-tests-3/geography]

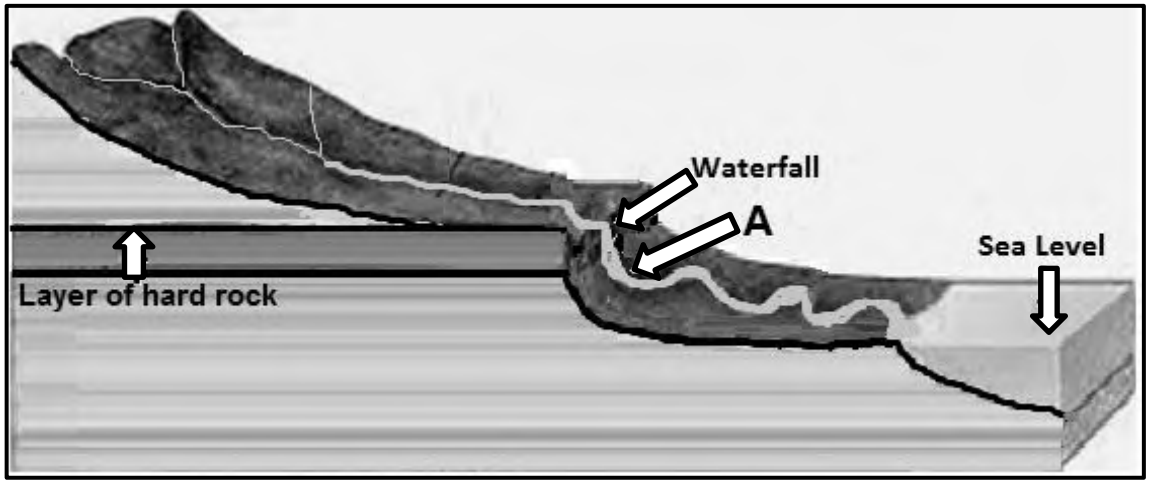

FIGURE 2.6: RIVER PROFILE

[Adapted from https://www.google.com/search?q=photograph+of+an+ungraded+river+profile]

Downloaded from Stanmorephysics.com

FIGURE 3.1: MODELS OF URBAN STRUCTURE

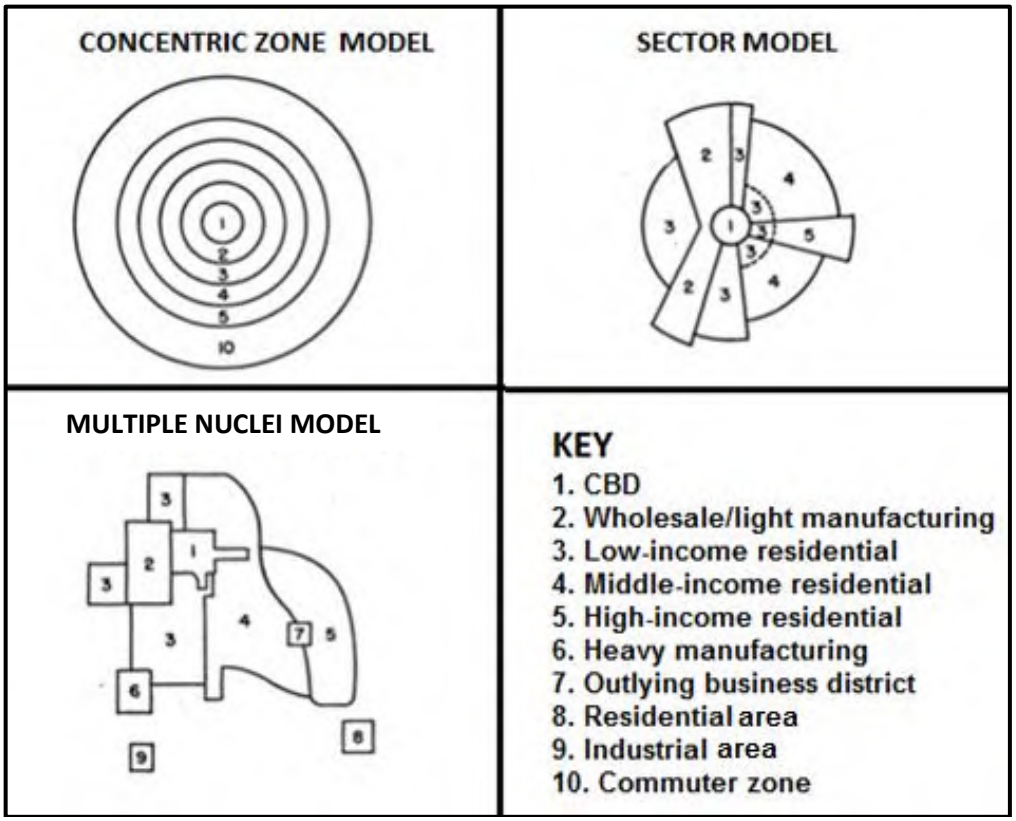

[Adapted from Davies 1981, https://geographycasestudysite]

FIGURE 3.3: RURAL DEPOPULATION

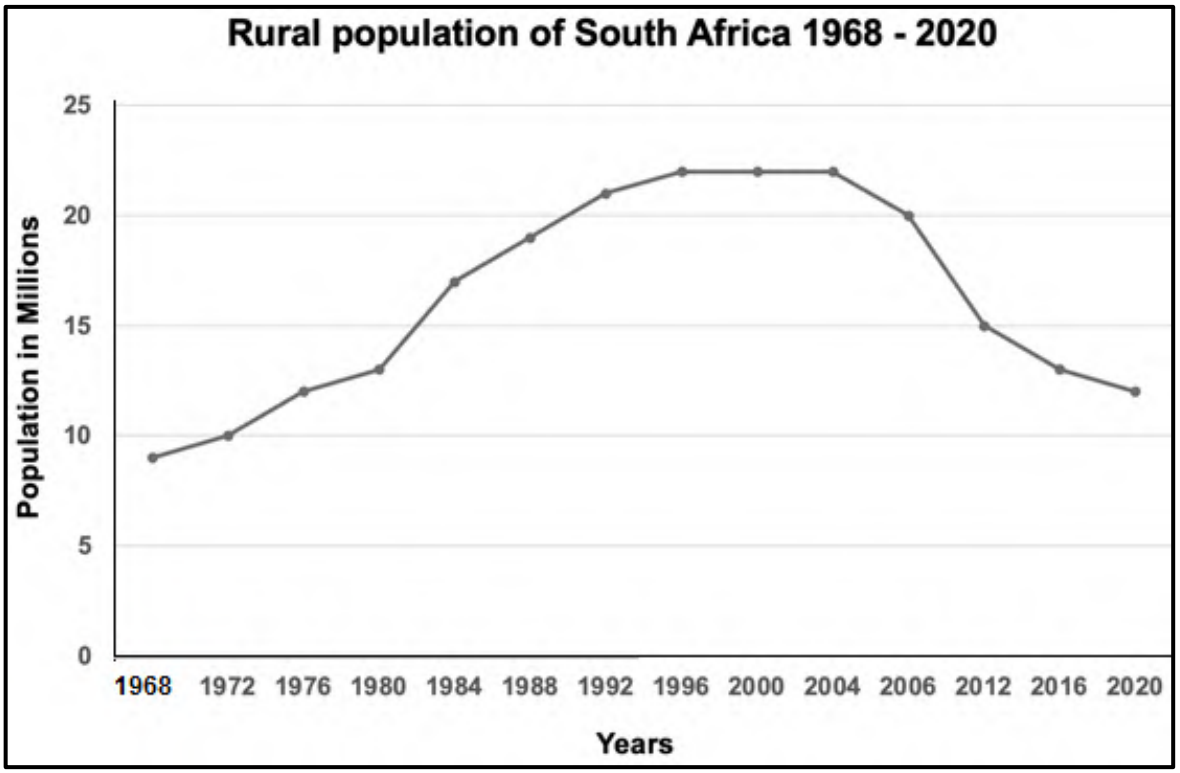

[Source: Examiner's graph]

Downloaded from Stanmorephysics.com

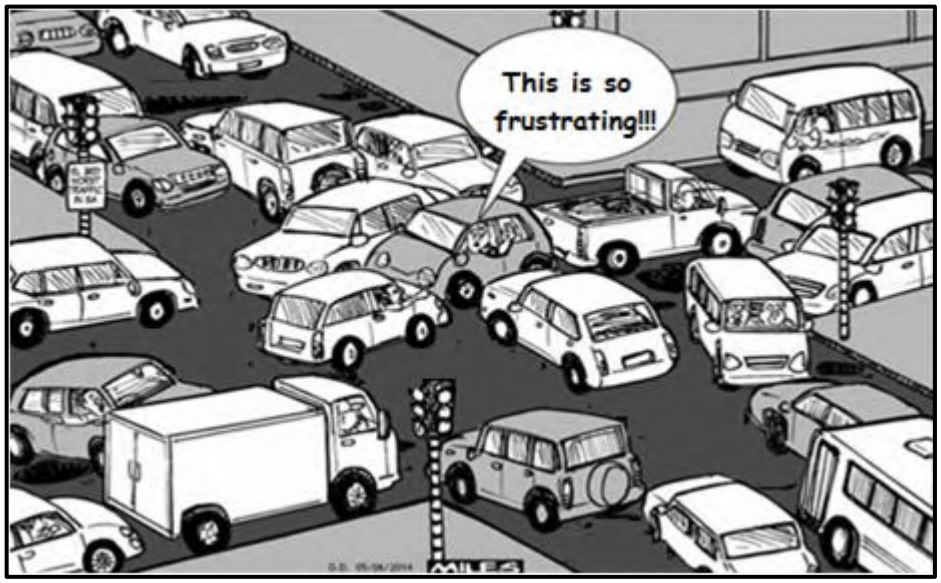

FIGURE 3.4: URBAN ISSUE RELATED TO RAPID URBANISATION

[Adapted from http://cartoonsbymiles.blogspot.com/2014/06/mixed-bag.html]

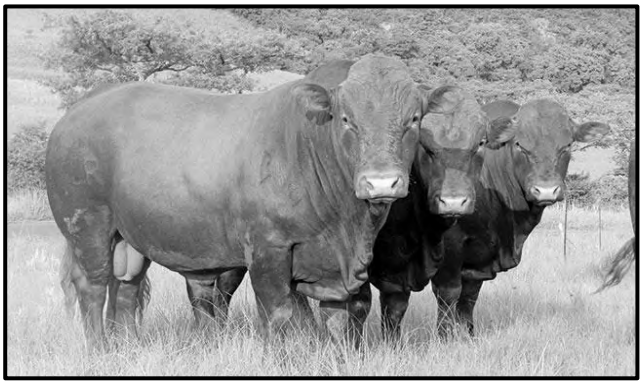

FIGURE 3.5: CATTLE FARMING IN SOUTH AFRICA

TOUGH TIMES NEED TOUGHER CATTLE

With the ongoing drought and foot-and-mouth disease outbreaks in South Africa, choosing the right cattle breed for production and breeding has never been more crucial. With its adaptability and high functional efficiency, Bonsmara cattle has proved itself the ideal breed to cope with, and thrive in, these challenging conditions.

The Bonsmara, bred for Africa's harshest conditions, has shown that it can adapt to the changing climate, reduced rainfall and warmer temperatures. The Bonsmara cow is capable of walking long distances to find grazing. The breed also adapts in both extensive and intensive agricultural environments.

[Source: https://www.farmersweekly.co.za/animals/cattle/tough-times-need-tougher-cattle/]

Downloaded from Stanmorephysics.com

FIGURE 3.6: PWV (GAUTENG) INDUSTRIAL REGION

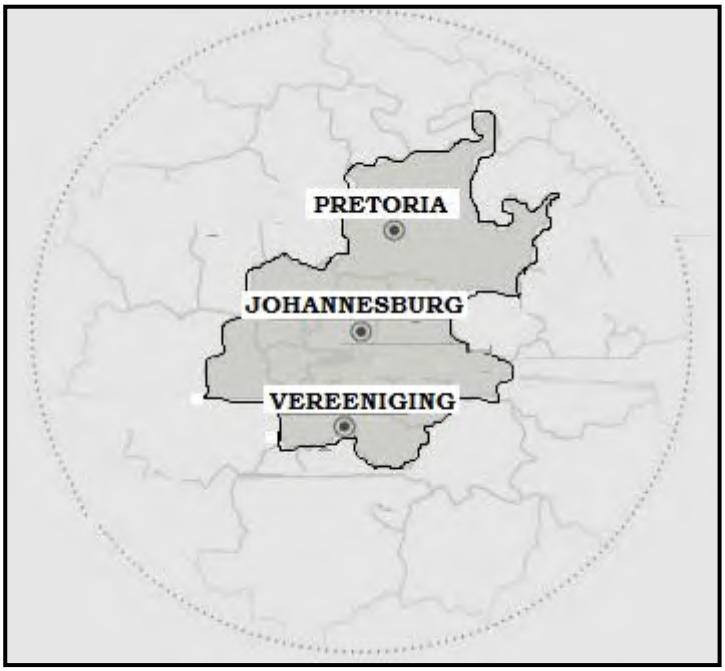

The PWV (Gauteng) Industrial Region is an integrated cluster of cities, towns and urban nodes that together make up the economic heartland of South Africa.

This region is the country's centre of trade within Southern Africa and beyond. PWV (Gauteng) produces more than 33,8% of the national GDP in current prices. PWV (Gauteng) is estimated to contribute about 45% of South Africa's total economic output.

Despite its importance, the PWV (Gauteng) region faces many challenges, such as water shortages and high levels of unemployment.

[Adapted from https://www.gcro.ac.za/about/the-gauteng-city-region/]

FIGURE 4.1: RURAL SETTLEMENT PATTERNS AND SHAPES

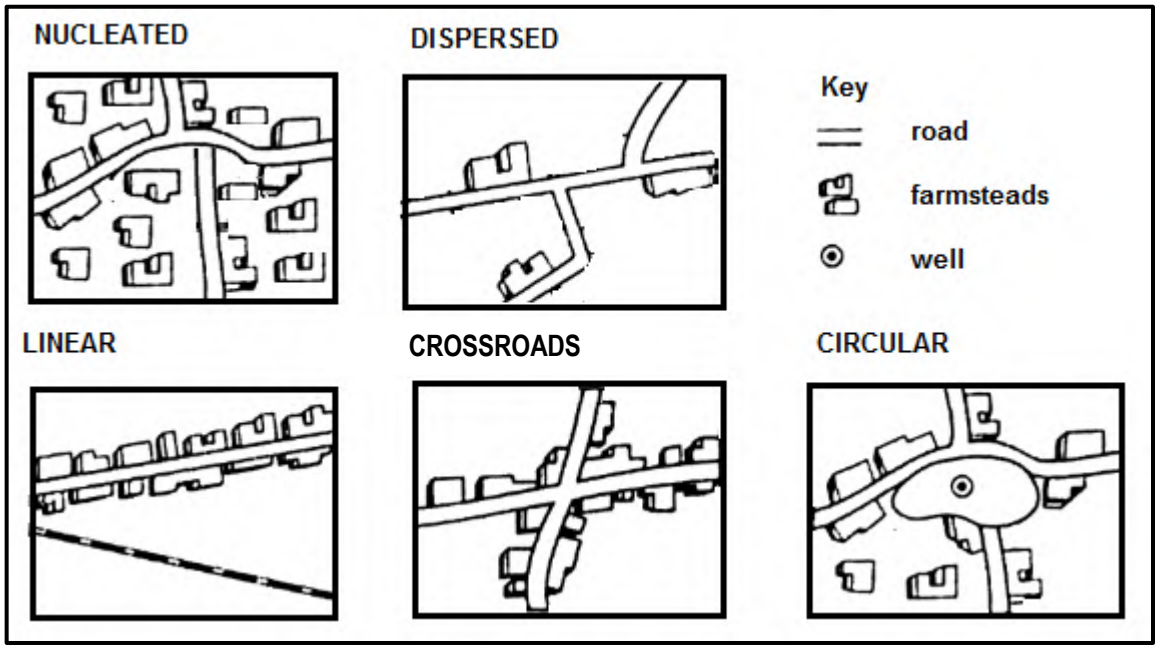

[Adapted from https://www.studyadda.com/current-affairs/human-settlements]

Downloaded from Stanmorephysics.com

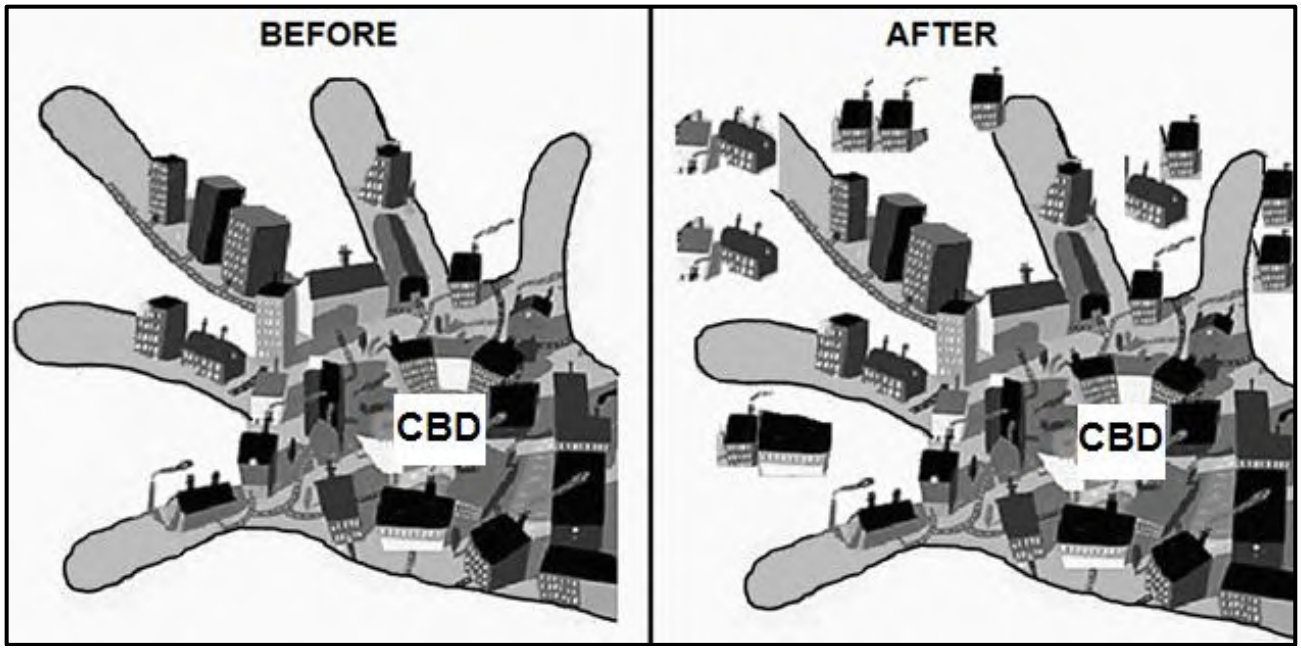

FIGURE 4.3: URBAN SPRAWL

[Adapted from https://theurbanweb.wordpress.com/finger-plan-in-copenhagen-urban-sprawl]

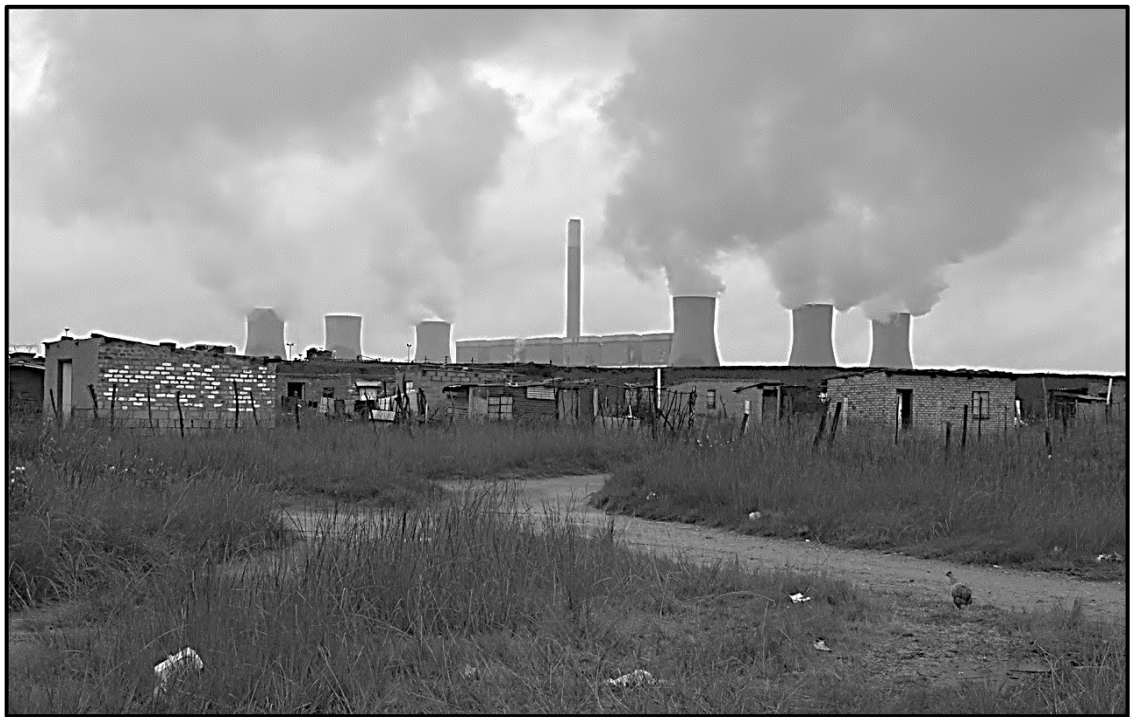

FIGURE 4.4: URBAN ENVIRONMENTAL JUSTICE ISSUE

[Adapted from https://pulitzercenter.org/reporting/south-africas-future-without-coal]

Downloaded from Stanmorephysics.com

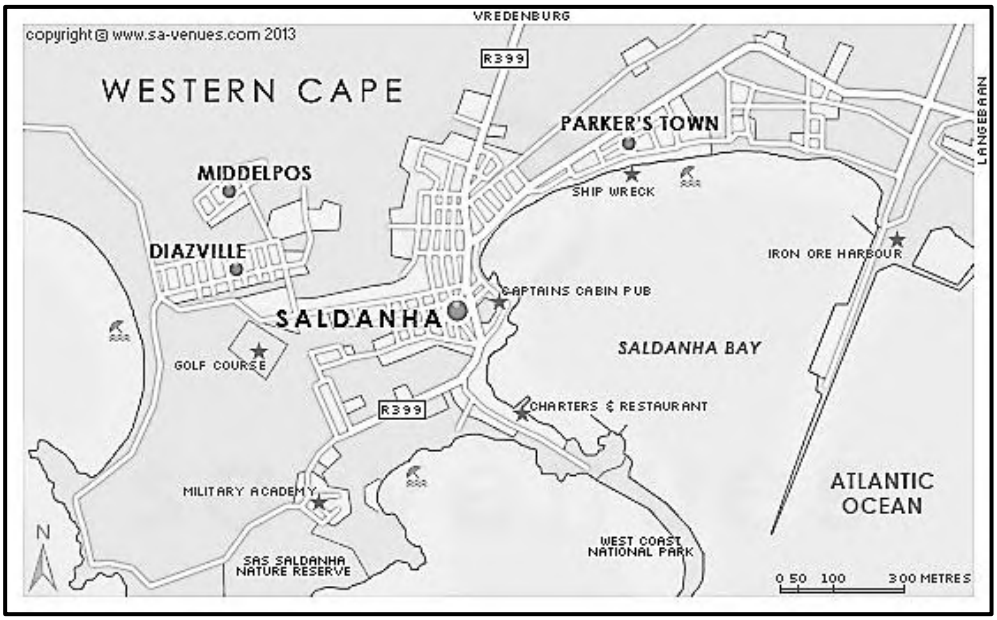

FIGURE 4.5: STRATEGIES FOR INDUSTRIAL DEVELOPMENT: THE SALDANHA BAY INDUSTRIAL DEVELOPMENT ZONE (SBIDZ)

NEW INVESTMENT IN THE SALDANHA BAY INDUSTRIAL DEVELOPMENT ZONE(SBIDZ)

The West Coast Corrosion Protection (WCCP) will nearly double their workforce as they position themselves to grow their already established business with the support of the SBIDZ fund.

As a small, local company in the corrosion protection and support services industry, the WCCP services a range of marine vessels in a number of ports across South Africa. Their new facility will provide a necessary base to expand their value and service offering to the maritime industry. It will open doors to new markets and customers.

The SBIDZ has, to date, signed 11 lease agreements with an investment value of over R3 billion. The development of the SBIDZ is key to unlocking the industrial potential of the West Coast, and Saldanha in particular.

Skills programmes initiated in the SBIDZ that focus on enterprise and contractor development have created a total of 2 199 individual training opportunities with 88% of participants having already graduated. Together with this, the local community benefits from social responsibility initiatives.

[Source: www.sbidz.co.za, https://www.sa-venues.com/maps/westerncape/saldanha.php]

Downloaded from Stanmorephysics.com

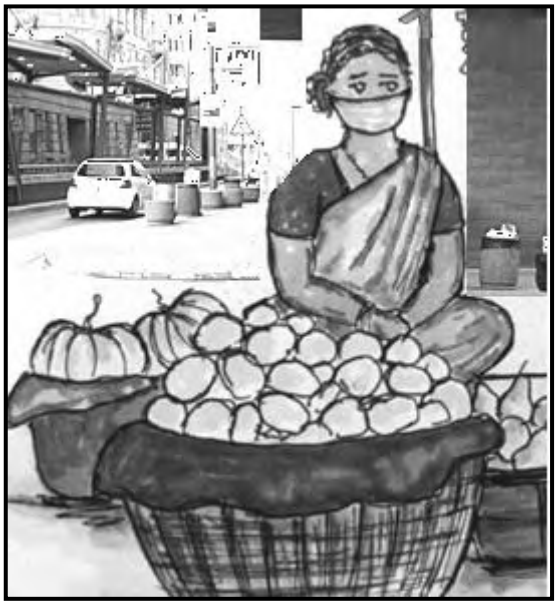

FIGURE 4.6: INFORMAL SECTOR

[Source: iol.co.za]

Informal trade is dominated by women in most countries.

South Africa's informal retail sector is made up of around 750 000 informal micro-retailers (mostly women) operating from home ('spaza' shops) and street vendors. They generate a total revenue of R31,8 billion per year.

Providing support to the informal sector could help South Africa relieve some of its unemployment pressures. There are few barriers to entering the informal sector. It provides in many of the local community's basic needs.

[Adapted from Citizenmatters-post-covid-16671]

Copyright reserved

Downloaded from Stanmorephysics.com

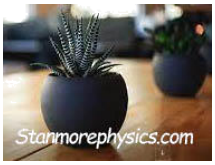

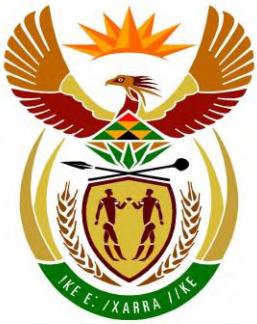

basic education

Department:
Basic Education
REPUBLIC OF SOUTH AFRICA

SENIOR CERTIFICATE/
NATIONAL SENIOR CERTIFICATE

GRADE 12

GEOGRAPHY P1

NOVEMBER 2020(2)

MARKING GUIDELINES

MARKS: 225

These marking guidelines consist of 24 pages.

Copyright reserved

Downloaded from Stanmorephysics.com

Marking Guidelines

The following marking guidelines have been developed to standardise marking in all provinces.

Marking

- ALL selected questions MUST be marked, irrespective of whether it is correct or incorrect
- Candidates are expected to make a choice of THREE questions to answer. If all questions are answered, ONLY the first three questions are marked.
- A clear, neat tick must be used: ✓
  - If ONE mark is allocated, ONE tick must be used: ✓
  - If TWO marks are allocated, TWO ticks must be used: ✓✓
  - The tick must be placed at the FACT that a mark is being allocated for
  - Ticks must be kept SMALL, as various layers of moderation may take place
- Incorrect answers must be marked with a clear, neat cross: ✗
  - Use MORE than one cross across a paragraph/discussion style questions to indicate that all facts have been considered
  - Do NOT draw a line through an incorrect answer
  - Do NOT underline the incorrect facts
- Where the maximum marks have been allocated in the first few sentences of a paragraph, place an **M** over the remainder of the text to indicate the maximum marks have been achieved

For the following action words, ONE word answers are acceptable: **give**, **list**, **name**, **state**, **identify**
For the following action words, a FULL sentence must be written: **describe**, **explain**, **evaluate**, **analyse**, **suggest**, **differentiate**, **distinguish**, **define**, **discuss**, **why**, **how**
The following action words need to be read within its context to determine whether a ONE word answer or FULL sentence is required: **provide**, **what**, **tabulate**

Totalling and transferring of marks

- Each sub-question must be totalled
  - Each question has six sub-sections, therefore six sub-totals per question required
  - Sub-section totals to be written in right hand margin at the end of the sub-section and underlined
  - Sub-total must be written legibly
  - Leave room to write in moderated marks on different levels
- Total sub-totals and transfer total to top left hand margin next to question number
- Transfer total to cover of answer book

Moderation

Marking on each level of moderation is done in the same way as the initial marking. All guidelines for marking must be adhered to.

If a mark for a sub-question is changed after moderation, the moderator must strike through the marker's mark and write down the new mark. ~~12~~ 16

Downloaded from Stanmorephysics.com

The total for the question must be re-calculated, and similarly be struck off and the new total to be written down.

6 3

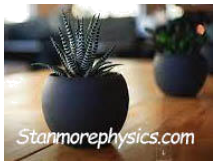

QUESTION 1

3

1.1.1 A (South Atlantic High) (1) ✓
1.1.2 B (Kalahari High) (1) ✓
1.1.3 B (South Indian) (1) ✗ **2**

1.2.1 Melting snow ✓
1.2.2 Mouth ✗
1.2.3 Third order ✓ **2**

1.3.1 Katabatic ✗
1.3.2 **1** occurs during the day while **2** occurs at night ✓✓

1.3.

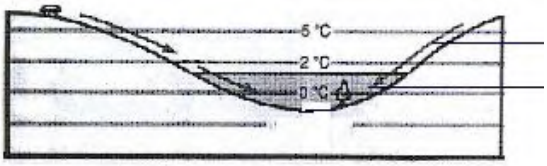

3 Cold air rolls down ✓ into ✓ the valley and forms an inversion

Air flows downslope ✓✓

6

1.4.1 Shape of front concave
Steep gradient of front ✓✗

1.4.2 Warm air undercuts the cold air ✗

1.4.3 Air behind the cold front is colder ✓✓ than the air in ✓ front. Cold air moves faster ✓✓ than warm air ahead of it. Cold front catches up with ✓ the ✓ warm front. **7**

1.5.1 (a) A river that only flows all year round ✗

(b) The river channel is wide ✗

(c) Regularity ✓✓ of rainfall and the soil type ✓✓ over which the streams flow. **4**

1.6.1 Gauteng ✓ and the Eastern Cape ✗

1.6.2 Mining waste dumped ✓ in the river and industries pollute ✓ the water.

1.6.3 The cost of food production will increase at it is costly to buy ✓✓ purified water. Farmers will have to buy more chemicals ✓✓ to purify water. Chemicals cost a lot and this ✓✓ will increase production costs. It will be costly to purify water ✓✓ for use in electricity generation. These costs will be included in electricity prices. Costs will increase the price of electricity during production. M There will be less clean water to generate hydro- electricity. **11**

Downloaded from Stanmorephysics.com

SECTION A: CLIMATE, WEATHER AND GEOMORPHOLOGY

QUESTION 1

1.1 1.1.1 A (1)

1.1.2 B (1)

1.1.3 A (1)

1.1.4 A (1)

1.1.5 B (1)

1.1.6 B (1)

1.1.7 B (1) (7 x 1) (7)

1.2 1.2.1 I (1)

1.2.2 E (1)

1.2.3 D (1)

1.2.4 G (1)

1.2.5 C (1)

1.2.6 A (1)

1.2.7 B (1)

1.2.8 H (1) (8 x 1) (8)

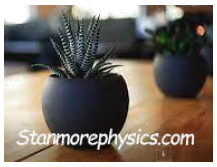

Downloaded from Stanmorephysics.com

1.3 1.3.1 Cold and warm fronts visible (Cold/Warm front visible) (1)
Presence of an occluded front (1)
Low pressure (less than 1000hPa) (1)
Presence of warm/cold sectors (1)
Mid-latitude cyclone is moving from west to east (as indicated by the symbol of the cold front) (1)
It is where a mid-latitude cyclone should be located in winter (date) (1)
[ANY ONE] (1 x 1) (1)

1.3.2 Convergence (meeting) of cold (dry) polar air and warm (moist) sub-tropical air masses (2)
Frictional drag (disturbances) occurs at the polar front (2)
[ANY ONE] (1 x 2) (2)

1.3.3 It is steered/driven by the westerly winds (2)
Located in the westerly wind belt (2)
Driven by jet streams (2)
[ANY ONE] (1 x 2) (2)

1.3.4 Steep pressure gradient (isobars are close together) (2)
Rapid upliftment of air mass (2)
Presence of cumulonimbus clouds (2)
Backing of wind (2)
[ANY ONE] (1 x 2) (2)

1.3.5 Cold front moves faster than the warm front (2)
Warm air sector narrows as the cold front undercuts it (2)
The cold front catches up with the warm front (at the apex) (2)
[ANY TWO] (2 x 2) (4)

1.3.6 Increased rainfall fills up dams/rivers/jo-jo tanks which impacts positively on the agricultural sectors (2)
Enables irrigation of winter crops which provides enough food for the local market (2)
More agricultural products (accept examples) available for manufacturing industries/export (2)
Low temperatures ideal for crops that thrive in cold conditions (2)
Cold conditions can kill pests that eat the crops (2)
More infiltration is causing a higher water table therefore ground water increases (2)
Supplies seasonal agricultural jobs (2)
Cleans polluted rivers as it is washed out pollution in river (2)
Improves pasturage for livestock grazing (2)
Soil fertility increases due to alluvium from flooding (2)
Contributes to food production/food security (2)
Availability of water for livestock (2)
[ANY TWO] (2 x 2) (4)

Downloaded from Stanmorephysics.com

1.4 1.4.1 B (1)
Accept Indian Ocean (1)
[ANY ONE] (1 x 1) (1)

1.4.2 Divergence of air from South Atlantic High to the trough of low pressure in the interior (2)
Anticlockwise rotation from South Atlantic High feeds in the cold air (2)
Cold air from above the Atlantic Ocean/Benguela current (2)
Air is dry due to limited evaporation (2)
[ANY ONE] (1 x 2) (2)

1.4.3 Cool dry air from the south west meets warm moist air from the north east (2)
Warm air is forced to rise rapidly over colder air and the rising air cools and condenses (cumulonimbus clouds form and thunderstorms occur) (2)
There is rapid rising of warm air along the east of the moisture front (2)
Moisture front covers an extensive linear area (NW to SE) (2)
[ANY TWO] (2 x 2) (4)

1.4.4 Torrential (Heavy) rainfall can cause extensive flooding (2)
Lightning can cause extensive fires (accept examples) (2)
Lightning can cause the death of people and livestock (2)
Hail can cause damage to property (2)
Gale force winds can damage property/infrastructure/crops/ uproot trees (2)
Flooding can lead to loss of human life/disrupt activities (2)
Crops will be destroyed by heavy rainfall (2)
Rainfall can destroy property and infrastructure (accept examples) (2)
There will be widespread soil erosion/loss of fertile soil due to heavy rainfall (accept examples) (2)
Poor visibility due to the heavy rainfall can cause accidents (2)
Ecosystems can be destroyed by flooding (2)
Loss of biodiversity due to destructive nature of the rain (2)
Economic destruction (accept explained examples) (2)
Social destruction (accept explained examples) (2)
Interruption of traffic/lack of visibility due to torrential rain (2)
[ANY FOUR] (4 x 2) (8)

1.5 1.5.1 At the point where the river enters the sea/river mouth/lakes (1) (1 x 1)

1.5.2 They are home to hundreds of millions of people (1) (1 x 1) (1)

1.5.3 Groundwater being pumped from aquifers (permeable rocks) (1) (1 x 1) (1)

Downloaded from Stanmorephysics.com

1.5.4 Deltas are a source of water (2)
Deltas sustain all ecosystems (2)
Deltas ensures biodiversity (2)
Deltas provide fertile farming land for agricultural activities/food production (2)
Tourism (leisure activities) opportunities are created by deltas and contributes to the economy (2)
Home to many people/settlement (2)
Can be part of water transport system (2)
Deltas are a source of protein (fish) (2)
Provides water for fishing and aquaculture (2)
[Accept candidates might write in the negative]
[ANY TWO] (2 x 2) (4)

1.5.5 Limit the number of people living on deltas to reduce the amount of water pollution (2)
Reduce infrastructural development on deltas (2)
Practice ecotourism to preserve deltas (2)
Regulate mariculture in and around deltas (2)
Reduce agricultural activity to protect the fertility of the soil (2)
Reduce irrigation to ensure high water levels in the delta (2)
Limit/regulate the extraction of groundwater beneath deltas (2)
Declare as conservation areas (2)
Educating the population residing in area about the significance of deltas (2)
Buffer (fencing off) delta areas (2)
Impose fines on those who pollute delta areas (2)
Sustainable farming methods (accept examples) (2)
Monitor/management upstream river development so rivers are not starved of sediments (2)
Build fewer dams upstream to allow more sediment to be carried in rivers (2)
Legislation to protect deltas (2)
Restrict no of hydroelectric power stations/dams/reservoirs which alter delta ecosystems (2)
Maintain vegetation and plantations in and around the delta (2)
Regular monitoring and testing of the water quality (River health programmes) (2)
[ANY FOUR] (4 x 2) (8)

Stanmorephysics.com

1.6 1.6.1 When a river erodes (downwards) again because it is re-energised (1)
[CONCEPT] (1 x 1) (1)

1.6.2 Lower course/Old stage (1) (1 x 1) (1)

Downloaded from Stanmorephysics.com

1.6.3 Wide floodplain (almost flat) (1)
Wide river valley (1)
Meanders are visible (1)
River enters the sea/river mouth (1)
Presence of terraces (1)
Evidence of lateral erosion (1)
At the sea/ocean (label) (1)
Entrenched meanders (1)
Shading shows a deepening of the river channel (1)
[ANY ONE] (1 x 1) (1)

1.6.4 Gradient is steeper (river flows down a slope) (2)
Turbulent flow (fast flowing river has more energy) after rejuvenation (2)
Increase in volume of water (2)
Results in a higher velocity after rejuvenation (2)
[ANY TWO] (2 x 2) (4)

1.6.5 (a) River channel has become deeper (2)
River channel has become wider (2)
River channel has become straighter (fewer meanders/curves/bends) (2)
River channel has steeper sides (2)
[ANY ONE] (1 x 2) (2)

(b) Meander loop has moved further downstream (2)
Meander downstream has disappeared (2)
Meander neck has become narrower (length and width of meander decreased) (2)
Meander is entrenched/incised/deepens (2)
[ANY ONE] (1 x 2) (2)

1.6.6 Increases the amount of silt in the dam (2)
Increased silt may damage the dam wall and cause it to collapse (2)
Silting negatively impacts on the biodiversity of dams (2)
Water holding capacity of dam reduced (2)
Less effective in controlling flood waters (2)
The increased volume and velocity of water may break the dam walls (2)
Increased in the cost of maintenance (2)
Water quality decreases when sediments are deposited (2)
[ANY TWO] (2 x 2) (4)
[75]

Downloaded from Stanmorephysics.com

QUESTION 2

2.1 2.1.1 Low pressure cell (1)

2.1.2 High pressure cell (1)

2.1.3 Low pressure cell (1)

2.1.4 Low pressure cell (1)

2.1.5 High pressure cell (1)

2.1.6 Low pressure cell (1)

2.1.7 High pressure cell (1)

2.1.8 High pressure cel (1) (8 x 1) (8)

2.2 2.2.1 D (1)

2.2.2 F (1)

2.2.3 G (1)

2.2.4 E (1)

2.2.5 H (1)

2.2.6 B (1)

2.2.7 C (1) (7 x 1) (7)

Downloaded from Stanmorephysics.com

2.3 2.3.1 Air circulation around cyclone is clockwise (1)
Date (April is late summer in the southern hemisphere) (1)
Mozambique/Mozambique channel/Madagascar/Maputo/Tanzania/Zambia is in the southern hemisphere (1)
It develops over the southern Indian Ocean (1)
[ANY ONE] (1 x 1) (1)

2.3.2 The warm air temperatures above the sea/warm ocean (+26.5°C) (Mozambique/Agulhas) current generates more evaporation (2)
Mozambique channel located close to the equator (2)
Mozambique channel is in the Indian ocean which is warmer (2)
[ANY ONE] (1 x 2) (2)

2.3.3 Increased moisture which will lead to rapid condensation (2)
Latent heat being released from rapid condensation would provide the energy for the system to move rapidly from **A** to **B** (2)
Wind intensity will change from gale force to hurricane strength because of the wind shear (change in wind speed and direction) (2)
Developed from a tropical depression into a tropical cyclone (2)
Eye has formed/intensified because of the decrease in air pressure (2)
Area covered by the eye increased in size (2)
Rainstorms increase as the eye wall and leading/forward quadrant approaches (2)
A is only a storm without an eye, **B** has an eye (2)
Pressure continues to drop as it moves towards **B** (intensified) (2)
[ANY TWO] (2 x 2) (4)

2.3.4 Source of moisture is reduced as it moves over the land (2)
Friction with the land surface would decrease the wind speed (2)
Moves away from warmer waters/cold dry air enters the system (2)
[ANY TWO] (2 x 2) (4)

2.3.5 The coastline of Mozambique will be subjected to wind and water erosion which will reshape the coastline (2)
More coastal rocks will become exposed limiting human activities (2)
Strong winds and torrential rain will destroy sand dunes which are essential for ecosystems and biodiversity (destroys natural coastal vegetation) (2)
Bay areas along the coastline would become shallower as a result of excess silting and restricts development (2)
Blockage of waterways by sand deposits decreases access to coastlines (2)
The coastline will be steeper and become inaccessible to tourists (2)
[ANY TWO] (2 x 2) (4)

2.4 2.4.1 An area of high temperature over the city that decreases towards the rural area/phenomenon that makes urban areas hotter than their surroundings (1)
[CONCEPT] (1 x 1) (1)

Downloaded from Stanmorephysics.com

2.4.2 'the global focus of city infrastructure planning has been on cars' (1)
'getting as many people as possible into tall buildings' (1)
'Heat comes from decades of poor planning' (1)
'office blocks overcrowding their occupants' (1)
'tarred roads criss-crossing' (1)
'big cement slabs' (1)
[ANY TWO] (2 x 1) (2)

2.4.3 Subsiding air at night pushes the warm air closer to buildings in the city which results in more heat being concentrated (in a smaller area) (2)
Weaker convection currents at night concentrates the heat island effect (2)
Subsiding air traps the heat between buildings (2)
[ANY TWO] (2 x 2) (4)

2.4.4 Plant more trees to absorb more carbon dioxide (2)
Establish roof gardens/vertical gardens on high rise buildings (2)
Create parks/greenbelts in the urban area (2)
Reduce carbon emissions in urban areas by making use of solar energy (2)
Reduce carbon emissions in urban areas by making use of wind energy (2)
Replace concrete/tar surfaces with cobble stones which allow infiltration of water and cooling through evaporation (2)
Promote urban farming that will result in more evapotranspiration and cooling of temperatures (2)
Use of public transport/cycling to reduce the number of vehicles on the roads (2)
Reduce the number or vehicles on the road (accept examples) (2)
Use of reflective paint on buildings and roofs (2)
Reducing our carbon footprint through recycling and re-using of products (2)
Modernisation of buildings with greener materials (accept examples) (2)
Implementing energy saving strategies (accept examples) (2)
Encourage the use of hybrid cars which produce no pollution (2)
Use of catalytic converters in motor vehicles (2)
Creation of water features (accept examples) (2)
Green policy to be included in all legislation (2)
Awareness/education campaigns on green policies (2)
Incentives for going green/eco-friendly products (accept examples)
[ANY FOUR – ACCEPT QUALIFIED EXAMPLES] (4 x 2) (8)

2.5 2.5.1 Process in which one river captures/robs the headwaters of another river (1)
[CONCEPT] (1 x 1) (1)

2.5.2 1 – elbow of capture (1)
2 – wind/dry gap (1) (2 x 1) (2)

2.5.3 Flowing over a steeper gradient (accept examples) (1)
Flowing over softer rocks (1)
Increase in the volume of water (accept examples) (1)
Headward erosion (1)
[ANY TWO] (2 x 1) (2)

Downloaded from Stanmorephysics.com

2.5.4 Headwaters of the misfit stream was cut off by the captor stream through the process of headward erosion (2)
It continued to flow (after the wind/dry gap) with a reduced supply of water (2)
(2 x 2) (4)

2.5.5 Volume of water in the river will increase (2)
Velocity (speed) of the river increases (2)
Increases the erosive power of the river (2)
Ability to transport a bigger load (2)
Rate of deposition is lowered (2)
Possibility of flooding increases (2)
River discharge is turbulent (2)
[ANY THREE] (3 x 2) (6)

2.6 2.6.1 Ungraded (1) (1 x 1) (1)

2.6.2 It has an uneven profile (2)
Presence of temporary base level of erosion/knickpoint/waterfall (plunge pool) (2)
Presence of resistant (hard) rock (2)
Multi concave profile (2)
[ANY ONE] (1 x 2) (2)

2.6.3 Riverbed is uneven and causes turbulent flow, which encourages erosion (2)
The steeper gradient will result in an increase in erosion (2)
It has obstacles (knickpoint/waterfall/temporary base levels) along the river that causes erosion (2)
The falling water is causing undercutting at the base of the waterfall (accept examples of erosional processes that occur at the base of the waterfall (plunge pool)) (2)
The softer rock at the base of the waterfall erodes faster (2)
[ANY TWO] (2 x 2) (4)

2.6.4 Downward/Vertical erosion dominates in the upper course causing a steep valley slope (2)
Headward erosion removes temporary base levels of erosion in the upper course (2)
Downward/Vertical erosion removes temporary base levels (waterfall) in the upper course (2)
This material is then transported downstream (2)
Discharge of the river increases in middle course causing lateral erosion (2)
Gradient in the middle course becomes less steep (2)
Deposition dominates in the lower course because the gradient is gentle (2)
Deposited materials fill up lakes and dams (2)
The river profile will now develop a concave shape from upper to lower course (2)
Equilibrium between erosion and deposition will maintain (result in) a graded profile (2)
[ANY FOUR] (4 x 2) (8)
[75]

Downloaded from Stanmorephysics.com

SECTION B: RURAL AND URBAN SETTLEMENTS AND ECONOMIC GEOGRAPHY OF SOUTH AFRICA

QUESTION 3

3.1 3.1.1 Sector (1)

3.1.2 Concentric zone (1)

3.1.3 Sector (1)

3.1.4 Multiple nuclei (1)

3.1.5 Concentric zone (1)

3.1.6 Multiple nuclei (1)

3.1.7 Sector (1) (7 x 1) (7)

3.2 3.2.1 C (1)

3.2.2 B (1)

3.2.3 C (1)

3.2.4 A (1)

3.2.5 B (1)

3.2.6 D (1)

3.2.7 B (1)

3.2.8 D (1) (8 x 1) (8)

Downloaded from Stanmorephysics.com

3.3 3.3.1 Decrease in population numbers in rural areas (1)
[CONCEPT] (1 x 1) (1)

3.3.2 21-23 million (1) (1 x 1) (1)

3.3.3 Decrease (in population numbers) (1) (1 x 1) (1)

3.3.4 Less people paying for municipal services (market) resulting in less municipal services available (2)
Decrease in customers/buying power as people leave the rural areas (2)
Results in businesses closing and an increase in unemployment (2)
Closing of basic services (accept examples) (2)
Brain drain as skilled people leave the area (2)
Less investment as the area becomes a ghost town (2)
Decrease in production as there are more old people and fewer labourers (2)
Increasing crime brings stress to the people living in the settlement/ increase in crime/ social ills on the (vulnerable) population left in rural areas (2)
Property values decrease (2)
Poverty increases (2)
Local economy stagnates results in less employment (2)
Increase in child headed families (2)
Higher dependency on social services (2)
Travel further to serviced towns (2)
[ANY TWO] (2 x 2) (4)

3.3.5 Unemployment due to businesses closing down (2)
Mechanisation requires less manual labour and leads to unemployment (2)
Increase in crime due to lack of policing (2)
Lack of recreational/cultural/entertainment facilities due to lack of investment (2)
Increase in poverty due to unemployment/low salaries (2)
Poor basic services (accept examples) due to less people/investment (2)
Travel long distances to access tertiary education (2)
Low salaries cause people to move to urban areas to seek better paying jobs (2)
Farm killings creates fear and forces farmers to move to urban areas (2)
The slow pace of finalising the land reform is frustrating and forces people to move (2)
Lack of professional services in the rural areas causes people to seek those services elsewhere (2)
Pull factors (from an uban perspective):
Accessibility to better and efficient services in urban areas (accept explained examples) (2)
Greater variety of recreational activities attracts young adults (2)
Higher standard of living/higher wages in urban areas due to dominant secondary and tertiary activities (2)
Greater job opportunities in urban areas due to high concentration of economic activities (2)
[ANY TWO - must qualify statement] (2 x 2) (4)

Downloaded from Stanmorephysics.com

3.3.6 Acceleration of land reform to enable the poor and landless to obtain land for farming (2)
Create job opportunities through the decentralisation of industries from urban areas (2)
Improve work conditions and salaries (2)
Change ownership of land from communal to private land ownership (2)
Employment will increase local market's buying power resulting in further businesses opening up (2)
Creating tourism opportunities that would lead to more revenue/business opportunities for rural community (2)
Improving services in rural areas (accept examples) (2)
Tax rebates and other incentives to attract industries to re-locate to the rural area (2)
Making cheaper industrial sites available (2)
Incentives (accept examples) for professional people coming to work in rural areas (2)
Improving infrastructure such as roads for people to easily access services (2)
Hosting festivals in the rural areas to create income (2)
Promote rural areas as peaceful with aesthetic beauty (2)
Examples of eco-tourism, eco-estates (2)
Development of retirement villages (2)
Introduce measures (accept examples) to reduce crime (2)
[ANY TWO] (2 x 2) (4)

3.4 3.4.1 Traffic congestion (1)
(1 x 1) (1)

3.4.2 Traffic is gridlocked/Traffic jam/Many cars (2)
(1 x 2) (2)

Downloaded from Stanmorephysics.com

3.4.3 High influx of people with cars that enter cities (2)
People living far from their working areas and as such are commuting daily (2)
Inefficient public transport system that cannot cope with commuter needs (2)
More vehicles on the road due to use of private motor vehicles (2)
Insufficient roads/lanes to cater for the additional vehicles on the road (2)
Expensive parking fees and shortage of parking space forces people to park on streets and as such blocks traffic (2)
Grid iron street patterns in older parts of the city that lead to the build-up of traffic because there are too many stops (2)
Narrow streets that do not allow for the smooth flow of traffic (2)
An influx of mini bus taxis that hold up traffic while picking up and off- loading passengers (2)
Intersections/unsynchronised robots create traffic congestion (2)
Poor road quality (potholes) can slow down traffic (2)
Poor maintenance of the roads (accept examples) (2)
Load shedding resulting in traffic lights not working resulting in traffic congestion (2)
Large concentration of economic activities in cities (2)
People go to work at the same time and also come from work the same time (2)
Service delivery protests (2)
[ANY TWO] (2 x 2) (4)

3.4.4 Daily road users experience increase in general stress levels (2)
Road rage becomes a daily occurrence (2)
There will be higher rate of accidents (2)
Employees arrive late at work (2)
Poor employer/employee relations associated with late arrival at work (2)
People can face disciplinary charges and even lose their jobs for being late (2)
Forced cancellation of some meetings (2)
Loss of productivity as hours lost due to traffic congestion (2)
Stop and start increase petrol consumption which is costly for motorists (2)
Increased maintenance costs for cars of motorists (2)
Motorists can be easy target of crime/hijacking/smash and grab (2)
Delay in the delivery of goods/services (2)
Respiratory diseases due to pollution from exhausts (2)
[ANY FOUR] (4 x 2) (8)

3.5 3.5.1 (Ongoing) drought (1)
Foot and mouth disease outbreak (1)
Changing climate (1)
Choosing the correct breed (1)
Walking long distances to find grazing (1)
[ANY ONE] (1 x 1) (1)

Downloaded from Stanmorephysics.com

3.5.2 They can adapt to the changing climate/reduced rainfall and warmer temperatures (1)
They can walk long distances to find grazing (1)
Adapts well in extensive and intensive agricultural environments (1)
With its adaptability and high functional efficiency (1)
[ANY TWO] (2 x 1) (2)

3.5.3 Provide government subsidies and grants (2)
Increase education and skills of farmers (2)
Provide access to funding from banks (2)
Government to intensify support by allocation of agricultural/veterinary services (2)
Land reform programmes where land is allocated to more farmers (2)
Create easier access to services and facilities (for example abattoirs) required for cattle farming (2)
More research to improve production (2)
Development of infrastructure for small scale farmers (2)
Regulation and subsidy of market prices (2)
[ANY TWO] (2 x 2) (4)

Downloaded from Stanmorephysics.com

3.5.4 Beef will become more affordable/cheaper prices (due to greater supply) (2)
Beef will be more accessible to all people (due to increased production) (2)
Beef will provide protein which is nutritious to the diets of many people (2)
Creates more job opportunities as more meat is available for processing resulting in income to buy nutritious food (2)
More meat will be available on the local market (due to increased production) (2)
A variety of other products associated with beef can be produced (2)
Decrease in the need to import expensive beef (2)
More exports result in more local production creating job opportunities (2)
[ANY FOUR] (4 x 2) (8)

3.6 3.6.1 Johannesburg (1) (1 x 1) (1)

3.6.2 33.8% of the national GDP in current prices (1)
45% of SA's total economic output (1) (2 x 1)
(2)

3.6.3 Abundant raw materials from towns found near industries (2)
Availability of cheaper energy supply mined in local area and transmitted over short distances by ESKOM (2)
Availability of water and strategic water transfer schemes (2)
Well established transport infrastructure in the form of road, rail and air to access raw materials and markets (2)
Available flat land facilitates easy construction of infrastructure (2)
Pretoria as an administrative capital marketed the region for industrial development (2)
Availability of skilled/unskilled labour from high population (2)
Large population serving as a base for buying power/market (2)
Many institutions for skills development and research (2)
Railway linked to Maputo harbour for exports (2)
[ANY TWO] (2 x 2) (4)

3.6.4 (a) This region generally does not receive enough rainfall during the year (2)
High evaporation rates reduces the water supply (2)
There is high competing demand for water from different sectors of the economy (2)
High concentration of people in the region increases the demand of water for domestic use (2)
Poor management (accept examples) of existing water resources reduces the supply even further (2)
Water transfer schemes are costly (2)
[ANY ONE] (1 x 2) (2)

Downloaded from Stanmorephysics.com

(b) Water transfer schemes allow for water to be transferred to PWV (Gauteng) Industrial Region (2)
Tugela Vaal water transfer scheme allows water from the Tugela River in KZN to be transferred to the Vaal Dam (2)
Lesotho Highlands project allows water from the Katse Dam to be transferred to the Vaal Dam (2)
Recycling of water puts less pressure on the usage of the water (2)
Water restrictions (2)
Higher tariffs to limit the usage of water increasing (2)
[ANY ONE] (1 x 2) (2)

(c) High influx of people from other parts of South Africa (2)
High influx of illegal immigrants exceeding amount of employment opportunities available (2)
Increase in unskilled labour force (2)
Lack of Fourth Industrial Revolution skills (2)
Retrenchments due to unstable economic climate (2)
COVID-19 restrictions and protocols (2)
Industries use machinery/robots to do work which replaces people (2)
Lack of work experience (2)
[ANY TWO] (2 x 2) (4)
[75]

QUESTION 4

4.1 4.1.1 Dispersed (1)

4.1.2 Nucleated (1)

4.1.3 Dispersed (1)

4.1.4 Dispersed (1)

4.1.5 Crossroads (1)

4.1.6 Circular (1)

4.1.7 Linear (1)

4.1.8 Crossroads (1) (8 x 1) (8)

Downloaded from Stanmorephysics.com

4.2 4.2.1 B (1)

4.2.2 D (1)

4.2.3 D (1)

4.2.4 B (1)

4.2.5 C (1)

4.2.6 C (1)

4.2.7 B (1) (7 x 1) (7)

4.3 4.3.1 The uncontrolled/unplanned/formless expansion of an urban area (1)
[CONCEPT] (1 x 1) (1)

4.3.2 The new buildings (in after diagram) don't follow an organised/planned pattern (2)
Invasion into the surrounding rural areas (2)
Houses between the fingers have developed (2)
New buildings have been constructed in the outskirts/rural urban fringe (2)
[ANY ONE] (1 x 2) (2)

4.3.3 It is difficult to control the development of informal settlements which results from a high level of urbanisation (2)
They have limited control over privately owned land (2)
They do not have the capacity to control the influx of people into urban areas (2)
They do not have the budget and time to plan urban areas in a controlled manner (2)
Interference of political parties/Illegal invasion of land (2)
Some municipal officials sell land illegally/ corruption (2)
Land invasion on unoccupied land (2)
Legal protocols make it difficult for local authorities to impose the law (2)
High demand to locate in urban areas (2)
[ANY TWO] (2 x 2) (4)

Downloaded from Stanmorephysics.com

4.3.4 An influx of motor vehicles would cause an increase in air pollution (2)
Decentralisation of industries into the area contributes to global warming (2)
An increase in population/vehicle numbers adds to the noise/land pollution (2)
Industries in areas dumping waste water in nearby rivers (water pollution) (2)
Infrastructural and housing development necessitates the clearing of vegetation (2)
This would decrease the availability of oxygen (clean air) in the area (2)
Deforestation and a lack of vegetation cover would cause increased runoff and soil erosion (2)
Changes in the local microclimate due the removal of vegetation (2)
Aesthetic beauty of the area would be diminished (2)
The habitat for ecosystems in the area would be compromised (2)
There would be a loss of biodiversity (2)
An increase in population will cause water pollution due to lack of services (2)
Infiltration is reduced affecting the water table negatively (2)
Waste management becomes difficult resulting in (various forms of) pollution (2)
Artificial surfaces lead to flash flooding due to reduced infiltration (2)
[ANY FOUR] (4 x 2) (8)

4.4 4.4.1 When the environment is treated in a manner that threatens to harm its existence/pollution of the natural environment/destruction of the natural environment (1)
[CONCEPT] (1 x 1) (1)

4.4.2 Air pollution (1) (1 x 1)
(1)

4.4.3 Smoke from industries/power station being released into the atmosphere (1)
Steam/smoke from cooling towers (1)
[ANY ONE] (1 x 1) (1)

4.4.4 It is polluting the atmosphere/diminished air quality (2)
Increases temperature of the earth/global warming/ozone depletion (2)
Increases chemicals like sulphur dioxide in the air which causes acid rain (2)
Acid rain lowers the soil fertility (2)
Soot deposits are found on exposed objects (2)
Polluted air increases the rate of smog (2)
[ANY TWO] (2 x 2) (4)

4.4.5 People will suffer from health problems such as asthma and cancer (2)
It will result in increased medical costs for the local community (2)
The formation of smog causes visibility problems (2)
Acid rain over the long term will negatively affect buildings/soil/vegetation (2)
Exploitation of labour might be done on the vulnerable job seekers (2)
[ANY TWO] (2 x 2) (4)

Downloaded from Stanmorephysics.com

4.4.6 Use of renewable/non-conventional sources of energy will have less impact on the health of people (2)
Stricter control by local authorities on the levels of air pollution on a regular basis (2)
Fines imposed on factory owners for exceeding the pollution levels (2)
Incentives on tax rebates for factory owners who comply (2)
Create more green spaces and parks in the urban area (2)
Stacks of factories to be built higher so that pollutants can be dispersed into the upper atmosphere (2)
Put filters in factory stacks to reduce the amount of pollutants emitted (2)
Promote awareness campaigns/education regarding clean energy resources (2)
Promote industrial decentralisation to reduce pollution in the area (2)
[ANY TWO] (2 x 2) (4)

4.5 4.5.1 West Coast Corrosion Protection/WCCP (1) (1 x 1) (1)

4.5.2 Corrosion protection (1)
It will service a range of marine vessels (1)
[ANY ONE] (1 x 1) (1)

4.5.3 Natural bay (natural port) (1)
Flat land (1)
Large amount of space available (1)
[ANY ONE] (1 x 1) (1)

4.5.4 Road network in Saldanha Bay will be extended/upgraded (2)
Road network linking Saldanha Bay to other areas will be extended/upgraded (2
Harbour facilities will be improved and extended (2)
Railway network in the vicinity will be upgraded for the transport of bulky goods (2)
Bridges will be constructed to facilitate easier movement of goods/people (2)
Links between the different modes of transport (accept examples) improves accessibility/facilitate economic growth in the region (2)
[ANY TWO] (2 x 2) (4)

Downloaded from Stanmorephysics.com

4.5.5 **Positive:**
Create employment opportunities (2)
Increased earning potential (2)
Greater skills development based on greater demand (2)
Possible potential for promotions (2)
Improved working conditions and employee benefits associated with working with large companies (2)
Upliftment of standard of living/multiplier effect (2)
Alleviate poverty (2)
Negative:
Skilled workers from other areas are preferred above the locals of the area (2)
Smaller local businesses in direct competition with the investors might close with possible job losses (2)
Locals in the area might not have the necessary qualifications for the employment opportunities (2)
Susceptible to corruption, nepotism, bribery in order to secure jobs (2)
[ANY TWO] (2 x 2) (4)

4.5.6 Development of more facilities (accept explained examples) (2)
Improvement in services (accept explained examples) (2)
Learnerships/Bursaries for the youth in the community (2)
Sports/Recreational/Cultural sponsorships (2)
Partnerships with the community to reduce crime and youth empowerment (2)
Feeding schemes for disadvantaged members of the community (2)
Provision of PPE's/ medicines in cases of disease outbreaks (2)
Skills development programs (2)
Improvement of infrastructure (accept explained examples) (2)
Funding/Create community employment projects (2)
Local people should be given preference to employment opportunities (2)
Funding and upgrading of local schools (2)
Funding environmental cleaning projects (2)
[ANY TWO] (2 x 2) (4)

4.6 4.6.1 (Street) vendor/hawker (1)
Spaza shop (1)
[ANY ONE] (1 x 1) (1)

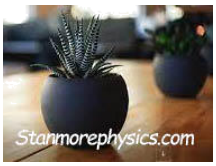

4.6.2 750 000 (1) (1 x 1) (1)

4.6.3 'There are few barriers to entering the informal sector' (1)
'Operating from home (spaza-shops)' (1)
[ANY ONE] (1 x 1) (1)

Downloaded from Stanmorephysics.com

4.6.4 Women have to fulfil domestic duties and the informal sector allows them to do both from home (2)
There are few barriers to entering the informal sector (2)
The informal market is lucrative and provide easy employment opportunities (2)
Smaller number of women have the required education and technical skills for jobs in the formal sector (2)
Women normally have to head up households (breadwinners) as single mothers (2)
Flexible hours allow women to perform business and domestic duties (2)
Gender inequality in the workplace causes less women to be employed (2)
[ANY TWO] (2 x 2) (4)

4.6.5 Creates employment for (local) people that cannot find employment in the formal sector (2)
People are able to earn an income which increases buying power, resulting in an increase in the production of goods (2)
Informal sector businesses purchase goods to sell from the formal sector increasing their market (2)
Multiplier effect stimulates other formal businesses (2)
Businesses in the formal sector sub-contract people from the informal sector creating more employment (2)
By buying goods (accept examples) they pay VAT, this contributes to the tax of the country (2)
Goods that are sold are cheap and affordable creating a bigger market thus increasing production and trade (2)
The informal sector engages in partnerships with formal businesses (accept examples) that stimulates business (2)
People employed in the informal sector develop entrepreneurial skills needed in the economy (2)
[ANY FOUR] (4 x 2) (8)
[75]

TOTAL: 225

Copyright reserved